Chapter 13
Probability
Exercise 13.1

Question1

Given that E and F are events such that P (E) =0.6, p (F) = 0.3 and P (E ∩ F) = 0.2, find PE|F) and P (F|E)

Solution:

Given P (E) = 0.6, P (F) = 0.3 and P (E ∩ F) = 0.2
We know that by the definition of conditional probability,
$P(A|B) = \frac{P(A \cap B)}{P(B)}$
By substituting thevalues we get
$P(E|F) = \frac{P(E \cap F)}{P(F)} = \frac{0.2}{0.3} = \frac{2}{3}$
And => $P(E|F) = \frac{P(E \cap F)}{P(F)} = \frac{0.2}{0.3} = \frac{1}{3}$

Question2

Computer P (A | B), if P (B) = 0.5 and P (A ∩ B) = 0.32

Solution:

Given: P (B) = 0.5 and P (A ∩ B) = 0.32
We know that by definition of conditional probability,
$P(A|B) = \frac{P(A \cap B)}{P(B)}$
Now by substituting the values we get
$P(A|B) = \frac{0.32}{0.5} = \frac{32}{50} = \frac{16}{25}$

Question3

If P (A) = 0.8, P (B) = 0.5 and P (B |A) = 0.4, find
(i) P (A ∩ B)
(ii) P (A |B)
(iii) P (A ∪ B)

Solution:

Given P (A) = 0.8, p (B) = 0.5 and P (B |A) = 0.4
(i) we Know that by definition of conditional probability,
$P(B|A) = \frac{P(A \cap B)}{P(A)}$

P (A ∩ B) = P (B | A) P (A)
P (A ∩ B) = 0.4 x 0.8
P (A ∩ B) = 0.32
(ii) We know that by definition of conditional probability,
$P(A|B) = \frac{P(A \cap B)}{P(B)}$
Now substituting the values, we get
=> $P(A|B) = \frac{0.32}{0.5} = 0.64$
P(B|A) = 0.64
(iii) Now, ∴ P (A ∪ B) = P (A) + P (B) – P (A ∩ B)
Substituting the values, we get
P (A ∪ B) = 0.8 + 0.5 – 0.32 = 1.3 – 0.32
P (A ∪ B) 0.98

Question 4

Evaluate P (A ∪ B), if 2P (A) = P (B) = 5/13 and P (A |B) = 2/5.

Solution:

Given: $2P(A) = P(B) = \frac{5}{13}$ and $P(A|B) = \frac{2}{5}$
$P(B) = \frac{5}{13}$, $P(A) = \frac{5}{13x2} = P(A|B) = \frac{2}{5}$.... (i)
We know that by definition of conditional probability,
$P(A|B) = \frac{P(A \cap B)}{P(B)}$
P (A ∩ B) = P (A| B) P (B)
$P(A \cap B) = \frac{2}{5} x \frac{5}{13} = \frac{2}{13}$ ....(ii)
Now, P (A ∗ B) = P (A) + P (B) – P (A ∩ B)
$P(A \cup B) = \frac{5}{26} + \frac{5}{13} - \frac{2}{13} = \frac{5\ 10-4}{26} = \frac{15-4}{26}$
$P(A \cup B) = \frac{11}{26}$

Question 5

if (A) = 6/11 and p (A ∩ B) = 7/ 11, find
(i) P (A ∩ B)
(ii) P (A|B)
(iii) P (B|A)

Solution:

Given: $P(A) = \frac{6}{11}$, $P(B) = \frac{5}{11}$, $P(A \cup B) = \frac{7}{11}$
(i)We know that P (A * B) = P (A) + P (B) – p (A ∩ B)

P (A ∩ B = P (A) + P (B) – P (A ∪ B)

$P(A \cap B) = \frac{6}{11} + \frac{5}{11} + \frac{11-7}{11}$

$P(A \cap B) = \frac{4}{11}$

(ii) now, by definition of conditional probability,

$P(A/B) = \frac{P(A \cap B)}{p(B)}$

$P(A|B) = \frac{4/11}{5/11}$

$P(A|B) = \frac{4}{5}$

(iii) Again, by definition of conditional probability

$P(B|A) = \frac{P(A \cap B)}{P(A)}$

$P(B|A) = \frac{4/11}{6/11} = \frac{4}{6} = \frac{2}{3}$

$P(B|A) = \frac{2}{3}$

Determine p (E|F) in Exercises 6 to 9

Question 6

A coin is tossed three times, where
(i) E: head on third toss, F: heads on first two tosses
(ii) E: at least two heads f: at most two heads
(iii) E: at most two tails, F: at least on tail

Solution:

The sample space of the given experiment will be:
S = {HHH, HHT, HTH, THH, HTT, THT, TTH, TTT}
(i)Here, E: head on third toss
And F: heads on first two tosses
{E = HHH, HTH, THH, TTH} and F = {HHH, HHT}
$E \cap F$ = {HHH}
So, $p(E) = \frac{4}{8} = \frac{1}{2}$, $P(F0 = \frac{2}{8} = \frac{1}{4}$, $P(E \cap F) = \frac{1}{8}$
Now, we know that by definition of conditional probability,

$P(E|F) = \frac{P(E \cap F)}{P(F)}$

$P(E|F) = \frac{1/8}{1/4} = \frac{4}{8} = \frac{1}{2}$

$P(E|F) = \frac{1}{2}$

(ii) Here, E; at least two heads
And F: at most two heads
E = {HHH, HHT, HTH, THH} and f = {HHT, HTH, THH, HTT, THT, TTH, TTT}
$E \cap F$ = {HHT, HTH, THH}
So, $p(E) = \frac{4}{8} = \frac{1}{2}$, $P(F) = \frac{7}{8}$, $P(E \cap F) = \frac{3}{8}$
Now, we know that
By definition of conditional probability,

P(E|F) = $\frac{P\ \cap F\ )}{p\ (F)}$

P (E|F) = $\frac{3/8}{7/8} = \frac{3}{7}$

(iii) Here, Eat most two tails

And F: at least one tail

E = {HHH, HHT, HTH, THH, HTT, THT, TTH}

AND F = {HHT, HTH, THH, HTT, THT, TTH, TTT}

So, p(E) = $\frac{7}{8}$, p(F)o = $\frac{7}{8}$, $p\ (E \cap F) = \frac{6}{8} = \frac{3}{4}$

Now, we know that

By definition of conditional probability,

P(E|F) = $\frac{P\ (E \cap F)}{P\ (F)}$

P(E|F) = $\frac{3/4}{7/8} = \frac{6}{7}$

Question7

Two coins are tossed once, where
(i) E: tail appears on one coin, F: one-coin shows head
(ii) E: no tail appears F: no head appears

Solution:

The simple space of the given experiment is S = {HH, HT, TH, TT}

Here, E tail appears on one coin

And F: one coin shows head

E = {HT, TH}

E ∩ F = {HT, TH}

So, P€ = $\frac{2}{4} = \frac{1}{2}$, p(F) = $\frac{2}{4} = \frac{1}{2}$, p(E ∩ F) = $\frac{2}{4} = \frac{1}{2}$

Now, we know that by definition of conditional probability,

P9E|F) = $\frac{p(\cap F)}{p(F)}$

Substituting the values, we get

=. P(E|F) = $\frac{1/2}{1/2}$

P (E|F) = 1

(ii0 Here, E: no tail appears

And F: no head appears

E = {HH} and F = {TT}

E ∩ F = φ

So, p (E) = $\frac{1}{4}$, P(F) = $\frac{1}{4}$, P(E ∩ F) = $\frac{0}{4}$ = 0

Now, we know that by definition of conditional probability,

P (E|F) = $\frac{p(\ E\ )}{p(F)}$

Substituting the value, we get

P(E|F) = $\frac{0}{1/4}$

P (E|F) = 0

Question8

A die is thrown three times, E: 4 appears on the third toss, F: 6 and 5 appears Respectively on first two tosses.

Solution:

The simple space has 216 outcomes, where each element of the sample space has 3 entries and is of the form (x, y, z) where$1 \leq x, y, z \leq 6$.
Here, E: 4 appears on the third toss

$$E = \begin{Bmatrix} (1,1,4), (1,2,4), (1,3,4), (1,4,4), (1,5,4), (1,6,4), \\ (2,1,4), (2,2,4), (2,3,4), (2,4,4), (2,5,4), (2,6,4) \\ (3,1,4), (3,2,4), (3,3,4), (3,4,4), (3,5,4), (3,6,4), \\ (4,1,4), (4,2,4), (4,3,4), (4,4,4), (4,5,4), (4,6,4), \\ (5,1,4), (5,2,4), (5,3,4), (5,4,4), (5,5,4), (5,6,4), \\ (6,1,4), (6,2,4), (6,3,4), (6,4,4), (6,5,4), (6,6,4) \end{Bmatrix}$$

Now, F: 6 and 5 appears respectively on first two tosses
F = {(6,5,1), (6,5,2), (6,5,3), (6,5,4), (6,5,5), (6,5,6)}
$E \cap F = \{(6, 5, 4)\}$
So, $p(E) = \frac{36}{216}$, $p(F) = \frac{6}{216}$, $p(E \cap F) = \frac{1}{216}$
Now, we know that by definition of conditional probability,
$P(E|F) = \frac{P(E \cap F)}{p(F)}$
Now, by substituting the value we get
$P(E|F) = \frac{1/216}{6/216} = \frac{1}{6}$
$P(E|F) = \frac{1}{6}$

Question9

Mother, father and son line up at random for a family picture E: son on one end, F: father in middle

Solution:

Let M denote mother, F denote father and S denote son/
Then, the sample space for the given experiment will be:
S = {MFS, SFM, FSM, MSF, SMF, FMS}
Here, E Son on one end
And F: father in middle
E = (MFS, SFM, SMF, FMS,} and F = {MFS, SFM}
$E \cap F$ = {MFS, SFM}
SO, p€ $= \frac{4}{6} = \frac{2}{3}$, $p(F) = \frac{2}{6} = \frac{1}{3}$, $p(E \cap f) = \frac{2}{6} = \frac{1}{2}$

Now, we know that by definition of conditional probability,

$P(E|F) = \frac{P(E \cap F)}{p(F)}$

Now, by substituting the value we get

$P(E|F) = \frac{1/3}{1/3} = 1 +$

$P(E|F) = 1$

Question10

A black and a red dice are rolled.
(a) Find the conditional probability of obtaining a sum greater than 9, given that the Black die resulted in a 5.
(b) Find the conditional probability of obtaining the sum 8, given that the red die resulted in a number less than 4.

Solution:

Let B denote black coloured die and R denote red coloured die
Than the sample space for the given experiment will be:

$$S = \begin{Bmatrix} (B1, R1), (B1, R2), (B1, R3), (B1, R4), (B1, R5), (B1, R6) \\ (B2, R1), (B2, R2), (B2, R3), (B2, R4), (B2, R5), (B2, R6) \\ (B3, R1), (B3, R2), (B3, R3), (B3, R4), (B3, R5), (B3, R6) \\ (B4, R1), (B4, R2), (B4, R3), (B4, R4), (B4, R5), (B4, R6) \\ (B5, R1), (B5, R2), (B5, R3), (B5, R4), (B5, R5), (B5, R6) \\ (B6, R1), (B6, R2), (B6, R3), (B6, R4), (B6, R5), (B6, R6) \end{Bmatrix}$$

(a)Let A be the event of 'obtaining a sum greater than 9' and B be the event of 'getting a 5 on black die'.

Then, $A = \{(B4, R6), (B5, R5), (B5, R6), (B6, R4), (B6, R5), (B6, R6)\}$

And $B = \{(B5, R1), (B5, R2), (B5, R3), (B5, R4), (B5, R5), (B5, R6)\}$

$P(A) = \frac{6}{36} = \frac{1}{6}$, $P(B) = \frac{6}{36} = \frac{1}{6}$, $P(A \cap B) = \frac{2}{36} = \frac{1}{18}$

Now, we know that by definition of conditional probability,

$P(A|B) = \frac{P(A \cap B)}{P(B)}$

Now by substituting the values we get

$P(A|B) = \frac{1/18}{1/6} = \frac{6}{18} = \frac{1}{3}$

$P(A|B) = \frac{1}{3}$

(b) Let A be the event of 'obtaining a sum 8' and 8 be the event of 'getting a number less than 4 on red die'.

Then, $A = \{(B2, R6), (B2, R1), (B3, R5), (B4, R4), (B5, R3), (B6, R2)\}$

$$B = \begin{Bmatrix} (B1, R1), (B2, R1), (B3, R1), (B4, R1), (B5, R1), (B6, R1) \\ (B1, R2), (B2, R2), (B3, R2), (B4, R2), (B5, R2), (B6, R2) \\ (B1, R3), (B2, R3), (B3, R3), (B4, R3), (B5, R3), (B6, R3) \end{Bmatrix}$$

And

$A \cap B = \{(B5, R3), (B6, R2)\}$

So, $P(A) = \frac{5}{36}$, $P(B) = \frac{18}{36} = \frac{1}{2}$, $P(A \cap B) = \frac{2}{36} = \frac{1}{18}$

Now, we know that

By definition of conditional probability,

$P(A|B) = \frac{P(A \cap B)}{p(B)}$

Now by substituting the values we get

$P(A|B) = \frac{1/18}{1/2} = \frac{1}{9}$

$P(A|B) = \frac{1}{9}$

Question11

A fair die is rolled. Consider events E = {1, 3, 5}, F = {2, 3} and G = {2, 3, 4, 5}
Find
(I) P (E|F) and P (F|E)
(Ii) P (E|G) and P (G|E)
(iii) P ((E ∪ F) |G| and P ((E ∩ F) |G|

Solution:

The simple space for the given experiment is S = {1,2,3,4,5,6}

Here, E = {1,3,5}, F = {2,3} and G = {2,3,4,5} ……. (i)

$P(E) = \frac{3}{6} = \frac{1}{2}$, $P(F) = \frac{2}{6} = \frac{1}{3}$, $P(G) = \frac{4}{6} = \frac{2}{3}$ …… (ii)

Now, $E \cap F) = \frac{1}{6}$, $P(F \cap G) = \frac{2}{6} = \frac{1}{3}$, $P(E \cap G) = \frac{2}{6} = \frac{1}{3}$ ……. (iv)

(i) We know that by definition of conditional probability,

$P(E|F) = \frac{P(E \cap F)}{p(F)}$

$P(E|F) = \frac{1/6}{1/3} = \frac{3}{6} = \frac{1}{2}$ [Using (ii) and (iv)]

$P(E|F) = \frac{1}{2}$

Similarly, we have

$P(E|F) = \frac{P(F \cap E)}{p(E)} = \frac{1/6}{1/3} = \frac{3}{6} = \frac{1}{2}$ [Using (ii) and (iv)]

$P(E|F) = \frac{1}{2}$

(ii) We know that by definition of conditional probability,

$P(E|F) = \frac{P(E \cap F)}{p(F)}$

$P(E|G) = \frac{P(E \cap G)}{p(G)} = \frac{1/6}{1/3} = \frac{1}{2}$

$P(E|G) = \frac{1}{2}$

Similarly, we have

$P(E|G) = \frac{P(E \cap G)}{p(G)} = \frac{1/6}{1/3} = \frac{2}{3}$

$P(E|G) = \frac{2}{3}$

(iii) Clearly, from (i) we have

E = {1, 3, 5}, F = {2,3} and G = {2,3,4,5}

E ∪ F = {1, 2, 3, 5}

(E ∪ F) ∩ G = {2,3,5}

$P((E \cup F) \cap G) = \frac{3}{6} = \frac{1}{2}$

$P((E \cup F) \cap G) = \frac{1}{2}$ …… (v)
Now, we know that
By definition of conditional probability,
$P(E|F) = \frac{P(E \cap F)}{p(F)}$
$P((E \cup F)|G) = \frac{P((E \cup F) \cap G)}{P(G)} = \frac{1/2}{2/3} = \frac{3}{4}$[Using (ii) and (v)]
$P((E \cup F)|G) = \frac{3}{4}$
Similarly, we have $E \cap F = \{3\}$ [Using (iii)]
And $G = \{2,3,5\}$ [Using (i)]
$(E \cap F) \cap G = \{3\}$
=>$P((E \cup F)|G) = \frac{1}{6}$ ……..(vi)
So,
$P((E \cup F)|G) = = \frac{P((E \cup F) \cap G)}{P(G)} = \frac{1/2}{2/3} = \frac{3}{4}$[Using (ii) and (vi)]
$= \frac{P((E \cup F) \cap G)}{P(G)} = \frac{1}{4}$

Question12

Assume that each born child is equally likely to be a boy or a girl. If a family has two children, what is the conditional probability that both are girls given that (i) the youngest is a girl, (ii) at least one is a girl?

Solution:

Let B denote boy and G denote girl.
Then, the sample space of the given experiment is S = [GG, GB, BG ,BB }
Let E be the event that 'both are girls'
$E = \{GG\}$
$P(E) = \frac{1}{4}$
(I) Let F be the event that 'the youngest is a girl'.
$F = \{GG, BG\}$
$P(F) = \frac{2}{4} = \frac{2}{4}$….(i)
Now, $E \cap F = \{GG\}$
$P(E \cap F) = \frac{1}{4}$……(ii)
Now, we know that by definition of conditional probability,
$P(E|F) = \frac{P(E \cap F)}{p(F)}$
$P(E|F) = \frac{1/4}{1/2} = \frac{2}{4} = \frac{1}{2}$ [Using (i) and (ii)]
$P(E|F) = \frac{1}{2}$
(ii) Let H be the event that 'at least one is a girl'.
$H = \{GG, GB, BG\}$
$P(H) = \frac{3}{4}$ ……. (iii)
Now, $E \cap H = \{GG\}$

$P(E \cap H) = \frac{1}{4}$ …… (iv)

Now, we know that by definition of conditional probability,

$P(E|F) = \frac{P(E \cap F)}{p(F)}$

$P(E|H) = \frac{P(E \cap H)}{p(H)} \frac{1/4}{1/2} = \frac{2}{4} = \frac{1}{2}$ [Using (iii) and (iv)]

$P(E|H) = \frac{1}{3}$

Question13

An instructor has a questions bank consisting of 300 easy true / false questions, 200 difficult true / false questions, 500 easy multiple-choice questions and 400 difficult multiple-choice questions. If a question is selected at random from the question bank, what is the probability that it will be an easy question given that it us a multiple-choice question?

Solution:

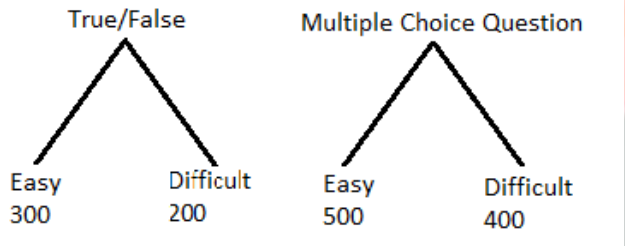

Here, there are two types of questions, True / false or Multiple-Choice Questions (T/F or MCQ), and each of them are divided into Easy and difficult type, as shows below in the tree diagram.

So, in all, there are, 500 T/F questions and 900 MCQs.

Also, there are 800 Easy questions and 600 difficult questions.

=> the sample space of this experiment has 500 + 9000 = 1400 outcomes.

Now, let E be the event of 'getting an Easy question' and F be the event of 'getting an MCQ'.

$P(E) = \frac{800}{1400} = \frac{8}{14}$ And $P(E) = \frac{900}{1400} = \frac{9}{14}$ ……(i)

Now, $E \cap F$ is the event of getting an MCQ which is easy.

Clearly, from the diagram, we know that there are 500 MCQs that are easy.

So, $P(E \cap F) = \frac{500}{1400}$ = ……. (ii)

Now, we know that by definition of conditional probability,

$P(E|F) = \frac{P(E \cap F)}{p(F)}$

=> $P(E|F) = \frac{5/14}{9/14} = \frac{5}{9}$ [Using (i) and (ii)]

=>$P(E|F) = \frac{5}{9}$

Question14

Given that the two numbers appearing on throwing two dice are different. Find the probability of the event 'the sum of number on the dice is 4'.

Solution:

The sample space of the given experiment is given below

$$S = \begin{Bmatrix} (1,1), (1,2), (1,3), (1,4), (1,5), (1,6), \\ (2,1), (2,2), (2,3), (2,4), (2,5), (2,6), \\ (3,1), (3,2), (3,3), (3,4), (3,5), (3,6), \\ (4,1), (4,2), (4,3), (4,4), (4,5), (4,6), \\ (5,1), (5,2), (5,3), (5,4), (5,5), (5,6), \\ (6,1), (6,2), (6,3), (6,4), (6,5), (6,6), \end{Bmatrix}$$

LetE be the event that 'the sum of numbers on the dice is 4' and F be the event that 'the two numbers appearing on throwing the two dice are different'.

=> E = {(1,3), (2,2),(3,1)}

$$F = \begin{Bmatrix} (1,2), (1,3), (1,4), (1,5), (1,6), \\ (2,1), (2,3), (2,4), (2,5), (2,6), \\ (3,1), (3,2), (3,4), (3,5), (3,6), \\ (4,1), (4,2), (4,3), (4,5), (4,6), \\ (5,1), (5,2), (5,3), (5,4), (5,6), \\ (6,1), (6,2), (6,3), (6,4), (6,5), \end{Bmatrix}$$

And

$E \cap F = \{(1,3), (3,1)\}$

$P(E) = \frac{3}{36} = \frac{1}{12}$, $P(F) = \frac{30}{36} = \frac{5}{6}$, $P(E \cap F) = \frac{2}{36} = \frac{1}{18}$ .....(i)

Now, we know that by definition of conditional probability,

$P(E|H) = \frac{P(E \cap H)}{p(H)}$

=> $P(E|H) = \frac{1/18}{5/6} = \frac{1}{15}$

=> $P(E|H) = \frac{1}{15}$

Question15

Consider the experiment of throwing a die, if a multiple of 3 comes up, throw the die again and if any other number comes, toss a coin. Find the conditional probability of the event 'the coin shows a tail', given that 'at least one die shows a 3'.

Solution:

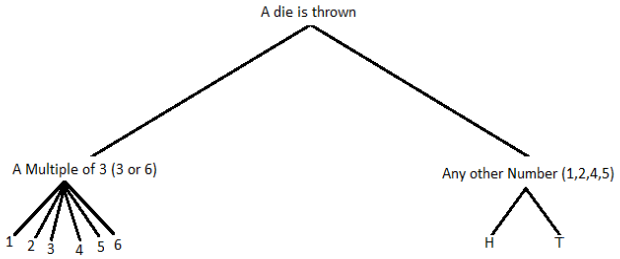

The experiment is explained below in the tree diagram:

Let E be the event that 'the coin shows a tail' and F be the event that 'at least one die shows a 3'.
=> E = {1T, 2T, 4T, 5T] and F = [(3,1), (3,2), (3,3), (3,4), (3,5), (3,6), (6,3)}
=> $E \cap F = \varphi \rightarrow P\langle E \cap F\rangle = 0$ .....(i)
Now, we know that by definition of conditional probability,
$P(E|H) = \frac{P(E \cap H)}{p(H)}$
=>$P(E|H) = \frac{0}{P(F)} = 0$ [Using (i)]
=> P(E|H) = 0

Question16

If P (A) = 1/2, P (B) = 0, then P (A|B) is
A. 0
B. ½
C. not defined
D. 1

Solution:

C. not defined
Explanation:
We know that by definition of conditional probability,
$P(A|B) = \frac{P(A \cap B)}{P(B)}$ .....(i)
Given: P (A) = ½
And P (B) = 0
=> Using (I), we have
$P(A|B) = \frac{P(A \cap B)}{0} = (A \cap B) \times \frac{1}{0}$, which is not defined.

Question17

If A and B are events such that P (A|B) = P(B|A), then
A. $A \subset B$ but $A \neq B$
B. A = B
C. $A \cap B = \phi$
D. P (A) = P (B)

Solution:

D. P (A) = P (B)
Explanation:
Given: P (A |B) = P ((B | A), …… (i)
Now, we know that b definition of conditional probability,
P(A|B) = $\frac{p(A\cap B)}{P(B)}$ ……. (ii)
P(B|A) = $\frac{P(A\cap B)}{P(A)}$ $\ldots\ldots\ldots(iii)$
Using (i), we have
P (A|B) = P(B|A)
$\frac{p(A\cap B)}{P(B)} = \frac{P(A\cap B)}{P(A)}$

$p\ (A) = P(B)$

Exercise.13.2

Question1

if P (A) = 3/5 and p(B) = 1/5, find p (A ∩ B) if A and B are independent events.

Solution:

Given p (A) = 3/5 and p (B) = 1/5
As A and B are independent events.
P (A ∩ B) = P (A). p 9B)
= 3/5 x 1/5 = 3/25

Question2

Two cards are drawn at random and without replacement from a pack of 52 playing cards. Find the probability that both the cards are black.
Solution:

Given a pack of 52 cards.
As we know there are 26 cards in total which are black. Let A and B denotes respectively the events that the first and second drawn cards are black.
Now, p (A) = p (black card in first draw) = 26/52= ½
Because the second card is drawn without replacement so, now the total number of black cards will be 25 and total cards will be 51 that is the conditional probability of B
Given that A has already occurred.
Now, p (B/A) = P (black; card in second draw) = 25/51
Thus, the probability that both the cards are black
P (A $\cap B$) = ½ x 25/51 = 25/ 102
Hence, the probability that both the cards are black = 25/102

Question 3

A box of orange is inspected by examining three randomly selected oranges drawn without replacement. if all the three oranges are good, the box is approved for sale, otherwise, it is rejected. Find the probability that a box containing 15 oranges out of which 12 are good and 3 are bad ones will be approved for sale.

Solution:

Given a box of oranges.
Let A, B and C denotes respectively the events that the first, second and third drawn orange is good .
Now, p (A) p (good orange in first draw) = 12/15
Because the second orange is drawn without replacement so, now the total number of good oranges will be 11 and total oranges will be 14 that is the conditional probability of B given that has already occurred.
Now, p (B/A) = P (good orange in second draw) = 11/14
Because the third orange is drawn without replacement so, now the total number of good oranges will be 10 and total oranges will be 13 that is the conditional probability of C given that A and B has already occurred.
Now, p [(C/ AB) = P (good orange in third draw) = 10/13
Thus, the probability that all the oranges are good
P (A∩ B ∩ C) = 12/15 x 11/14 x 10/13 = 44/91
Hence, the probability that a box will be approved for sale = 44/91

Question4

A fair coin and an unbiased die are tossed. Let A be the event' head appears on the coin' and b be the event' 3 on the die'. Check whether A and B are independent events or not.

Solution:

Given a fair coin and an unbiased die are tossed.
We know that the sample space S:
S = {((H,1), (H,2), (H, 3), (H, 4), (H, 5), (H, 6), (T, 1), (T, 2), (T, 3), (T, 4), (T, 5), (T, 6)}
Let A be the event head appears on the coin:
A = = {((H,1), (H,2), (H, 3), (H, 4), (H, 5), (H, 6)}
P (A) = 6/12 = ½
Now, let B be the event 3 on the die
B = {(H, 3), (T, 3)}
P (B) = 2/12 = 1/6
As, A ∩ B = {(H, 3)}
P (A ∩ B) = 1/12 ……. (1)
And p (A). p(B) = ½ x 1/6 = 1/12 …. (2)
From (1) and (2) p (A ∩ B) = p (A)o. P (B)
Therefore, A and b are independent events.

Question 5

A die marked 1, 2, 3 in red and 4, 5, 6 in green is tossed. Let = A be the event, 'the number is even" and B be the event, the number is red" number is red' Are A and B independent?

Solution:

The sample space for the dice will be
S = {1, 2, 3, 4, 5, 6}
Let A be the event, the number is even:
A = {2, 4, 6}
P(A) = 3/6 = ½
Now, let B be the event, the number is red:
B =n {1,2,3}
P(B) = 3/6 = ½
As, a ∩ B = {2}
P (A ∩ B) = 1/6 .... (1)
And p (A). P(B) = ½ = ¼ .... (2)
From (1) and (2) p (A ∩ B) ≠ P (A). P(B)
Therefore, A and B are not independent events.

Question 6

let E and F be events with P€ = 3/5, P (F) = 3/10 and (E ∩ F) = 1/5 Are E and F independent?

Solution:

Given p (E) = 3/5, P(F) = 3/10 and p (E ∩ F) = 1/5
P (E) \. P(F) = 3/5 x 3/10 = 9/50 ≠ 1/5
P (E ∩ F) ≠ P €. P (F)
Therefore, E and F are not independent events.

Question7

Given that the events A and B are such that P (A) = ½, p (A ∪ B) = 3/5 and P (B) = p. find p of they are (i) mutually exclusive (ii) independent.

Solution:

Given P (A) = ½ P (A ∪ B) = 1/5 and p (B) = p
(I)Mutually exclusive
When A and B are mutually exclusive.
Then (A ∩ B) = ϕ
P (A ∩ B) = 0
As we know, P (A ∪ B) = P (A) + P(B) – p (A ∩ B)
3/5 = ½ + p -0
P = 3/5 – ½ = 1/10
(ii) independent
When A and B are independent.

P (A ∩ B) = P (A). P (B)
P (A ∩ B) = ½ p
As we know, p (A ∪ B) = P (A) + P(B) – p (A ∩ B)
3/5 = ½ + 2 – p/2
p/2 = 3/5 – ½
p = 2 x 1/10 = 1/5

Question 8

let A B be independent events with p (A) = 0.3 and P (B) = 0.4 find
(i) P (A ∩ B)
(ii) p (A ∪ B)
(iii) p (A|B)
(iv) p (B|A)

Solution:

Given P (A) = 0.3 and P (B) = 0.4
(i) P (A ∩ B)
When A and B are independent.
=> P (A ∩ B) = P (A). P (B)
=> P (A ∩ B) = 0.3 x 0.4
=> P (A ∩ B) = 0.12
(ii) P (A ∩ B)
As we know, P(A ∩ B) = P(A) + P (B) – P (A ∩ B)
=>(A ∩ B) = 0.3 x 0.4 – 0.12
=> P (A ∩ B) = 0.58
(iii) P(A|B)
As we know P(A|B) = $\frac{P(A \cap B)}{P(B)}$
=>P(A|B) = $\frac{0.12}{0.4}$
=>P(A|B) = 0.3
(iv) P (B|A)
As we know P (B|A) = $\frac{P(A \cap B)}{P(A)}$
=>P(A|B) = $\frac{0.12}{0.4}$
=>P(A|B) = 0.4

Question 9

if A and B are two events such that P (A) = ¼, P(B) = 1/2 and P (A ∩ B) = 1/8, find P (not A and not B).

Solution:

Given P(A) = ½ and P (A ∩ B) = 1/8
P (not A and not B) = P (A ∩ B)

As, {A' ∩ B' = (A ∩ B)]
= 1 - P (A ∩ B)
= 1 – [P (A) + P (B) – P (A ∩ B)]
= $1 - \left[\frac{1}{4} + \frac{1}{2} + \frac{1}{8}\right]$
= $1 - \left[\frac{5}{8}\right] = \frac{3}{8}$

Question10

Events A and B are such that P (A) = 1/2, P (B) = 7/12 and P (not A or not B) = ¼ Statewhether A and B are independent?

Solution:

Given P(A) = ½. P(B) = 7/12 and P (not A or not B) = 1/4
=>P (A ∪ B) = 1/4
=>P (A ∩ B) = 1/4
=> 1 - P (A ∩ B) = 1/4
=>P (A ∩ B) = 1 – 1/4
=>P (A ∩ B) = 3/4 …… (1)
And P (A), P(B) = ½ x 7/12 = 7/24 …. (2)
From (1) and (2) p (A∩ B) ≠ p (A). p (B)
Therefore, A and B are not independent events

Question 11

Given two independent events A and b such that p (A) = 0.3, p(B) = 0.6 Find
(i)p (A and B)
(ii) p (A and not B)
(iii) p (A or B)
(iv) P (neither A nor B)

Solution:

Given P (A) = 0.3, P = 0.6
(i) P (A and B)
As A and b are independent events.
P (A and B) = P (A∩ B) = P (A). P (B)
= 0.3 x 0.6
=0.18
(ii) P (A and not B)
P (A and not B) = P (A∩ B) = P(A∩ B)
= 0.3 – 0.18
= 0.112
(iii) P (A or B)
P (A or B) = P (A∪ B)

As we know, p (A∪ B) = P (A) + p (B) – p (A ∩ B)
P (A∪ B) = 0.3 + 00.6 - .018
P (A∪ B) = 0.72
(iv) P (neither A nor B)
P (neither A nor B) = P (A∩ B)
As, {A ∩ B' = (A ∪ B)}
P (neither A nor B) = ((A ∪ B))
= 1 – P (A ∪ B)
= 1 – 0.72
=0.28

Question12

A die is tossed thrice. Find the probability of getting an odd number at least once.

Solution:

Given a die is tossed thrice
Then the sample space S = {1, 2, 3, 4, 5, 6}
Let P (B) = probability of getting an even odd number in throw.
P (A) = 3/6 = ½
Let P (B) = probability of getting an even number.
P (B) = 3/6 = ½
Now, probability of getting an even number in three times = ½ x ½ x ½ = 1/8
So, probability of getting an odd number at least once
= 1 – probability of an odd number in no throw
= 1- probability of getting an even number in three times
= 1 – 1/8
∴ Probability of getting an odd number at least once = 7/8

Question 13

Two balls are drawn at random with replacement from a box containing 10black and 8 red balls. Find the probability that.
(i) both balls are red.
(ii) First ball is black and second is red.
(iii) one of them is black and other is red.

Solution:

Given A box containing 10 black and 8 red balls
Total number of balls are balls in box = 18
(i)Both balls are red
Probability of getting a red ball in first draw = 8/18 = 4/9
As the ball is replaced after first throw,
Hence, probability of getting a red ball in second draw = 8/18 = 4/9
Now, probability of getting both balls red = 4/9 x 4/9 = 16/ =81

(ii) first ball is black and second is red.
Probability of getting a black ball in first draw = 10/18 = 5/9
As the ball is replaced after first throw,
Hence, Probability of getting a red ball in second draw = 8/18 = 4/9
Now, Probability of getting first ball is black and second is red = 5/9 x5/9 = 20/81
(iii) One of them is black and other is red.
Probability of getting a black ball in first draw – 10/18 = 5/9
As the ball is replaced after first throw,
Hence, probability of getting a red ball in second draw = 8/18 = 4/9
Now, probability of getting first ball is black and second is red = 5/9x 4/9 = 20/81
Probability of getting a red ball in first draw = 8/18 = 5/9
As the ball is replaced after first throw,
Hence, Probability of getting a black ball in second draw = 10/18 = 5/9
Now, Probability of getting first ball is red and second is black = 5/9 x 4/9 = 20/81
Therefore, Probability of getting first ball is black and second is red + Probability of getting first Ball is red and second is black
= 20/81 + 20/81 = 40/81

Question 14

Probability of solving specific problem independently by A and B are 1/2 and 1/3 respectively.
If both try to solve the problem independently, find the probability that
(i) The problem is solved
(ii) Exactly one of them solves the problem.

Solution:

Given,
P(A) = Probability of solving the problem by A = 1/2
P(B) = Probability of solving the problem by B = 1/3
Because A and B both are independent.
=> P (A ∩ B) = P(A). P (B)
=> P (A ∩ B) = ½ x 1/3 = 1/6
P(A) = 1 – P (A) = 1 – 1 1/2 = 1/2
P(B) = 1 – P (B) = 1 – 1/3 = 2-3
(i) The problem is solved
The problem is solved, i.e. it is either solved by A or it is solved by B.
= P (A∪B)
As we know, P (A ∪ B) = P (A) + P(B) – P (A ∩ B)
=>P (A∪ B) = ½ + 1/3 – 1/6 = 4/6
=> P (A ∪ B) = 2/3
(ii) Exactly one of them solves the problem
That is either problem is solved by A but not B or vice versa
That is P(A). P(B) + P(A). P(B)
= ½ (2/3) + ½ (1/3)
= 1/3 + 1/6 = 3/6

=> P (A), P(B) + P (A). P (B) = ½

Question15

One card is drawn at random from a well shuffled deck of 52 cards. in which of the Following cases are the events E and F independent?
(i)(E): 'the card drawn is a spade' F: 'the card drawn is an ace'
(ii)E: 'the card drawn is black' F: 'the card drawn is a king'
(iii) E:' the card drawn is a king or queen' F: the card drawn is a queen or jack'

Solution:

Given: A deck of 52 cards.
(i)in a deck of 52 cards, 13 cards are spade and 4 cards are ace and only one card is There which is spade and ace both.
Hence, P€ = the card drawn is a spade = 13/52 =1/4
P € = the card drawn is an ace = 4/52 = 1/13
P (E ∩ F) = the card drawn is a spade and both = 1/52 ....(1)
And P (E). P (F)
= ¼ x 1/13 = 1/52 ...92)
From (1) and (2)
=>P (E ∩ F) = P €. P (F)
Hence, E and F are independent events.
(ii) in a deck of 52 cards, 26 cards are black and 4 cards are king and only two card are There which are black and king both.
Hence, P (E) = the card drawn is of black = 26/52 = ½
P (F) = the card is a king = 4/52 = 1/13
P (E∩ F) = the card drawn is a black and king both = 2/52 = 1/26 ....(1)
And P€. P(F)
= ½ x 1/13 = 1/26 ... (2)
From (1) and (2)
=>p (E ∩ F) = P (E). P (F)
Hence, E and F are independent events.
(iii) In a deck of 52 cards, 4 cards are queen, 4 cards are king and 4 cards are jack.
Hence, P (E) = the card drawn is either king or queen = 8/52 = 2/13
P (F) = the card drawn is either queen or jack = 8/52 = 2/13
There are 4 cards which are either are either king or queen and either queen or jack.
P (E ∩ F) = the card drawn is either king or queen and either queen or jack = 4/52 = 1/13 ... (1)
AND P (E). P(F)
=2/13 X 2/13 =4/169.... (2)
FORM (1) and (2)
P (E∩F)≠P(E). P(F)
Hence E and F are not independent event.

Question16

in a hostel 60% of the student read Hindi newspaper 40% read English Newspaper and 20% read both Hindi and English newspaper. A student is selected at Random
(a)Find the probability that she reads neitherHindi or English newspaper.
(b) if she reads Hindi newspaper find the probability that she reads English Newspaper
(c) if she reads English newspaper find the probability that she reads Hindi newspaper

Solution:

Given:
Let H and E denote the number of students who read Hindi and English newspaper Respectively.
Hence P (H) = probability of student who read Hindi newspaper= 60/100 =3/5
P (E) = probability of student who reads English newspaper =40/100 =2/5
P (H ∩ E) = probability of student who read Hindi and English both newspaper = 20/100 =1/5
(a)Find the probability that she reads neither Hindi or English newspaper.
P (neither H nor E)
P (neither H nor E) = P (H' ∪ E')
As {H' ∩ E' = (H ∩ E)'}
P (neither A nor B) = P ((H ∩ E)]
= 1 – P (H ∪ E)
= 1 – [P (H) + P (E) – (H ∩ E)]
= 1 - $\left[\frac{3}{5}+\frac{2}{5}-\frac{1}{5}\right]$
= 1 – $\left[\frac{4}{5}\right]=\frac{1}{5}$
(b) if she reads Hindi newspaper find the probability that she reads English Newspaper.
P (E| H) = Hindi newspaper reading has already occurred and the probabilityThat she reads English newspaper is to find.
As we know p(E|H) = $\frac{p(H\cap E)}{P(H)}$
P(E|H) =$\frac{\frac{1}{5}}{\frac{3}{5}}=\frac{1}{5}\text{X}\frac{5}{3}$
P (E|H) = 1/3
(C) If she reads English newspaper find the probability that she reads Hindi Newspaper.
P (H|E) = English newspaper reading has already occurred and the probabilityThat she reads Hindi newspaper is to find.
As we know p (H|E) = $\frac{p(H\cap E)}{P(E)}$
P (H|E) = $\frac{\frac{1}{5}}{\frac{2}{5}}=\frac{1}{5}\text{X}\frac{5}{2}$
P (H|E) = $^{1}/_{2}$

Question17

The probability of obtaining an even prime number on each die when a pair of Dice is rolled is

A.0
B.$^1/_3$
C.$^1/_{12}$
D.$^1/_{36}$

Solution:

D. $^1/_{36}$
Explanation:
Given a pair of dice is rolled.
Hence the number of outcomes = 36
Let P (E) be the probability to get an even prime number on each die
As we know the only even prime number is 2.
So, E = {2, 2}
P E = $^1/_{36}$

Question18

Two event A and B will be independent, if
(A) A and B are mutually exclusive
(B) P (A'B') = [1 – P(A)] [1 –P(B)]
(C) P (A) = P (B)
(D) P (A) + P (B) =1

Solution:

(B) P (A'B') = [1 –P(A)] [1 –P(B)]
Explanation:
P (A'B') = [1 – P(A)] [1 –P (B)]
P (A'∩ B') = 1 – P (A) – P (B) + P(A) P (B)
1 – P (A ∪ B) = 1 –P (A) - P(B) + P (A) P (B)
[P (A) + P (B) -P (A + ∩ B)] =- P (A) –P(B) + P(A) P (B)
P (A) – P (B) + P (A ∩ B) = -P (A) – P (B) +P (A) P (B)
P (A ∩ B) = P (A). P(B)
Hence, it shows A and B are independent event.

Exercise 13.3

Question1

An contains 5 red and 5 black balls. A ball is drawn at random, its colour is Noted and is returned to the urn. Moreover, 2 additional balls of the colour drawn are Put in the urn and then a ball is drawn at random. What is that probability that the Second ball is red?

Solution:

Given urn contains 5 red and 5 black balls.
Let in first attempt the ball drawn is of red colour.
P (probability of drawing a red ball) = $^5/_{10}$= $^1/_2$
Now the two balls of same colour (red) are added to the urn then the urn contains 7 red
And 5 black balls.
P (probability of drawing a red ball) = $^7/_{12}$
Now let in first attempt the ball drawn is of black colour.
P (probability of drawing a black ball) = $^5/_{10}$ $^1/_2$
Now the two balls of same colour (black) are added to the urn then the contains 5 red and 7 black balls.
P (probability of drawing a red ball) = $^5/_{12}$
Therefore, the probability of drawing the second ball as of red colour is:

$$= \left(\frac{1}{2} \text{ x } \frac{7}{12}\right) + \left(\frac{1}{2} \text{ x } \frac{5}{12}\right) = \frac{1}{2}\left(\frac{7}{12} \text{ x } \frac{5}{12}\right) = \frac{1}{2} \text{ x } 1 = \frac{1}{2}$$

Question2

A bag contains 4 red and 4 black balls, another bag contains 2 red and 6 black balls. One of the two bags is selected at random and a ball is drawn from the bag which is Found to be red. Find the probability that the ball is drawn from the fist bag.

Solution:

Let E1 be the event of choosing the bag I, E2 be the event of choosing the bag say bag ll And A be the event of drawing a red ball.
Then p (E1) = p (E2) = $^1/_2$
Also, p (A|E1) = p (drawing a red ball from bag l) = $^4/_8$= $^1/_2$
And p (A |E2) = P (drawing a red ball from bag ll) = $^2/_8$= $^1/_4$
Now the probability of drawing a ball from bag l, being given that it is red, is p (E1| A).BY using Bayes' theorem, we have

$$P(E_1|A) = \frac{P(E_1).P(A|E_1)}{P(E_1).P(A|E_1)+P(E_2).P(A|E_2)}$$

$$= \frac{\frac{1}{2}.\frac{1}{2}}{\frac{1}{2}.\frac{1}{2}+\frac{1}{2}.\frac{1}{4}}$$

$$= \frac{\frac{1}{4}}{\frac{1}{4}+\frac{1}{8}}$$

$$= \frac{\frac{1}{4}}{\frac{3}{8}} = \frac{2}{3}$$

$$= P(E_1|A) = \frac{2}{3}$$

Question 3

Of the students in a collage, it is known that 60% reside in hostel and 40 % are day scholar (not residing in hostel). Previous year results report that 30% of all students who reside in hostel attain A grade and 20% of day scholars attain A grade in their annual examination. At the end of the year, one student is chosen at random from the collage and he has an A grade, what is the probability that the student is a hostel?

Solution:

Let E, be the event that student is a hostler, E_2 be the event that student is a day scholar and A be the event of getting A grade.

Then $P(E_1) = 60\% = \frac{60}{100} = 0.6$

And $P(E_2) = 40\% = \frac{400}{100} = 0.4$

Also, $P(A|E_1)$ = P (students who attain A grade reside in hostel) = 30% = 0.3

And $P(A|E_2)$ = P (students who attain A grade is day scholar) = 20% = 0.2

Now the probability of students who reside in hostel, being given he attain A grade, is $P(E_1|A)$.

By using Bayes' theorem, we have:

$$P(E_1|A) = \frac{P(E_1).P(A|E_1)}{P(E_1).P(A|E_1)+P(E_2).P(A|E_2)}$$

Substituting the values, we get

$$= \frac{0.6 \ x \ 0.3}{0.6 \ x \ 0.3+0.4 \ x \ 0.2}$$

$$= \frac{0.18}{0.18+0.08}$$

$$= \frac{0.18}{0.26} = \frac{18}{26} = \frac{9}{13}$$

$$P(E_1|A) = \frac{9}{13}$$

Question4

In answering a question on a multiple-choice test, a student either knows the answer or guesses. Let 3/4 be the Probability that he knows the answer and 1/4 be the probability that he guesses. Assuming that a student who guesses at the answer will be correct with Probability 1/4. What is the probability that the student knows the answer given that he answered it correctly?

Solution:

Let E_1 be the event that the student knows the answer, E_2 be the event that the student guesses the answer and A be the event that the answer is correct.

Then $P(E_1) = ¾$

And $P(E_2) = ¼$

Also, $P(A|E_1)$ = P (correct answer given that he knows) = 1

And $P(A|E_2)$ = P (correct answer given that he guesses) = ¼

Now the probability that he knows the answer, being given that answer is correct, is $P(E_1|A)$.

By using Bayes' theorem, we have:

$P(E_1|A) = \frac{P(E_1).P(A|E_1)}{P(E_1).P(A|E_1)+P(E_2).P(A|E_2)}$

Substituting the values, we get.

$= \frac{\frac{3}{4}.1}{\frac{3}{4}.1\frac{1}{4}.\frac{1}{4}}$

$= \frac{\frac{3}{4}}{\frac{3}{4}+\frac{1}{16}}$

$= \frac{\frac{3}{4}}{\frac{13}{16}} = \frac{12}{13}$

=>$P(E_1|A) = \frac{12}{13}$

Question 5

A laboratory blood test is 99% effective in detecting a certain disease when it is in fact, present. however, the test also yields a false positive result for 0.5% of the healthy person tested (i.e. if a healthy person is tested. Then, with probability 0.005, the test will imply he has the disease). If 0.1 percent of the population actually has the disease, what is the probability that a person has the given that his test result is positive?

Solution:

Let E_1 be the event that person has a disease, E_2 be the event person do not have a disease and A be the event that blood test is positive.

As E_1 and E_2 are the events which are complimentary to each other,

Then $P(E_1) + P(E_2) = 1$

$= P(E_2) = 1 - P(E_1)$

Then $P(E_1) = 0.1\% = 0.1/100 = 0.001$ and $P(E_2) = 1 - 0.001 = 0.999$

Also, $P(A|E_1)$ = P (result is positive given that person has disease) = 99% = 0.99

And $P(A|E_1)$ = P (result is positive given that person has no disease) = 0.5% = 0.005

Now the probability that person has a disease, give that his test result is positive is $P(E_1|A)$

By using Bayes' theorem, we have

$P(E_1|A) = \frac{P(E_1).P(A|E_1)}{P(E_1).P(A|E_1)+P(E_2).P(A|E_2)}$

Substituting the values, we get

$= \frac{0.001\ x\ 0.99}{0.001\ x\ 0.99+0.999\ x\ 0.005}$

$= \frac{0.00099}{0.00099\ +0.004995}$

$= \frac{0.00099}{0.005985} = \frac{990}{5985} = \frac{110}{665}$

=> $P(E_1|A) = \frac{22}{133}$

Question 6

there are three coins. One is a two headed coin (having head on both faces), another is a biased coin that comes up heads 75% of the time and third is an unbiased coin. One of the three coins is chosen at random and tossed, it shows heads, what is the probability that it was the two headed coin?

Solution:

Let E_1 be the event of choosing a two headed coin, E_2 be the event of choosing a biased coin and E_3 be the event of choosing an unbiased coin. Let A be the event that the coin shows head.
Then P (E_1) = P (E_2) = P (E_3) = 1/3
As we a headed coin has head on both sides so it will show head.
Also, P (A |E_1) = P (correct answer given that he knows) = 1
And P (A |E_2) = P (coin) shows head given that the coin is biased) = 75% = 75/100 = ¾
And P (A |E_3) = P (coin shows head given that the coin is unbiased) = ½
Now the Probability that the coin is two headed, being given that it shows head, is P (E_1|A) = P
By using Bayes' theorem, we have

$$P(E_1|A) = \frac{P(E_1).P(A|E_1)}{P(E_1).P(A|E_1)+P(E_2).P(A|E_2)+P(E_3).P(A|E_3)}$$

By substituting the values, we get

$$= \frac{\frac{1}{3}.1}{\frac{1}{3}.1\ \frac{1}{3}.\frac{3}{4}+\frac{1}{3}.\frac{1}{2}}$$

$$= \frac{\frac{1}{3}}{\frac{1}{3}(1+\frac{3}{4}+\frac{1}{2})}$$

$$= \frac{1}{\frac{9}{4}} = \frac{4}{9}$$

$$= P(E_1|A) = \frac{4}{9}$$

Question 7

An insurance company insured 2000 scooter drivers, 4000 car drivers and 6000 truckdrivers. The probability of an accidents is 0.01, 0.03 and 0.15 respectively. One of the insuredpersonmeets with an accident. what is the probability that he is a scooter driver?

Solution:

Let E1 be the event that the driver is a scooter driver, E2 be the event that the driver is aCar driver and E2 be the event that the driver is a truck driver. Let A be the event that
The person meets with an accident.
Total number of drivers = 2000 + 4000 + 6000 = 12000
Then p (E1) = 2000/12000 =1/6
P (E2) = 4000 / 12000 = 1/3
P(E3) 6000/12000 = ½
As we a headed coin has head on both sides so it will show head.
Also, P (A|E1) = P (accident of a scooter driver) = 0.01 = 1/100
And P(A|E2) = P (accident of a car drivers) = 0.03/ = 3/100
And P (A|E3) =p (accident of a truck driver) = 0.15 = 15 / 100 = 3/20
Now the probability that the driver is a scooter driver, being given that he met with an Accident, is P(E1|A).
By using Bayes' theorem, we have

$$P(E1|A)= \frac{P(E1).P(A|E1)}{P(E1).P(A|E1)+P(E2)+P(E2)+P(E3).P(A|E3)}$$

By Substituting the values, we get

$= \frac{\frac{1}{6}.\frac{1}{100}}{\frac{1}{6}.\frac{1}{100}+\frac{1}{3}.\frac{3}{100}+\frac{1}{2}.\frac{3}{20}}$

$= \frac{\frac{1}{600}}{\frac{1}{20}\left(\frac{1}{30}+\frac{1}{5}+\frac{3}{2}\right)}$

$= \frac{\frac{1}{30}}{\frac{52}{30}} = \frac{1}{52}$

=>P $(E_1|\ A) = \frac{1}{52}$

Question 7

A factory has two machines A and B. past record shows that machine A produced 60% of the items of output and machine B produced 40% of the items. Further 2% of the items produced by machine A and 1% produced by machine B were defecate. All the items are put into one stockpile and then one item is chosen at random from this and is found to be defective. What is the probability that it was produced by machine B?

Solution:

Let E_1 be the event that item is produced by A, E_2 be the event that item is produced by B and X be the event that produced product is found to be defective.

Then P (E_1) = 60% = 60/100 = 3/5

P (E_1 = 40% = 40/100 = 2/5

Also P $(X|E_1)$ = P (item is defective given that it is produced by machine A) = 2% = 2/100 1/50

And P $(X|E_2)$ = P (item is defective given that it is produced by machine B) = 1% = 1/100

Now the probability that item is produced by B being given that item is defective, is p $(E_2|A)$

BY using bayes' theorem, we have

P $(E_2|A) = \frac{P.P(E_2).((X|E_2)}{P(E_1).P(X|E_1)+P(E_2).((X|E_2)}$

By substituting the values, we get

$= \frac{\frac{2}{5}x\frac{1}{100}}{\frac{3}{5}x\frac{2}{100}+\frac{2}{5}x\frac{1}{100}}$

$= \frac{\frac{2}{5}x\frac{1}{100}}{\frac{1}{500}(6+2)} = \frac{2}{8}$

= P$(E_2|A) = \frac{1}{4}$

Question 9

Two groups are competing for the position on the Board of directors of a corporation. The probabilities that the first and the second groups will win are 0.6 and 0.4 respectively. Further, if the first group wins, the probability of introducing a new product is 0.7 and the corresponding probability is 0.3 if the second group.

Solution:

Let E_1 be the event that first groups win the competition, E_2 be the event that that second group wins the competition and A be the event of introducing a new product.
Then P (E_1) = 0.6 and P (E_2) = 0.4
Also, P (A |E_1) = P (introducing a new product given that first group wins) = 0.7
And P (A |E_2) = P (introducing a new product given that second groups wins) = 0.3
Now the probability of that new product introduced was by the second group, being given that a new product was introduced, is P (E_2 |A).
By using Bayes' theorem, we have

$= P(E_2|A) = \frac{P(E_1).P(A|E_1)}{P(E_1).P(A|E_1)+P(E_2).P(A|E_2)}$
Now by substituting the values we get
$= \frac{0.4\ x\ 0.3}{0.6\ x\ 0.7+0.4\ x\ 0.3}$
$= \frac{0.12}{0.42+0.12}$
$= \frac{0.12}{0.54} = \frac{12}{54} = \frac{2}{9}$
P $(E_2|\ A) = 2/9$

Question 10

Suppose a girl throws a die. If she gets a 5 or 6, she tosses a coin three times and notes the number of heads. If she gets 1, 2, 3 or 4, she tosses a coin once and notes whether a head or tail is obtained. If she obtained exactly one head, what is the probability that she threw 1, 2, 3 or 4 with the die?

Solution:

Let E_1 be the event that outcome on the die is 5 or 6, E_2 be the event that the outcome on the die is 1, 2, 3 or 4 and A be the event getting exactly head.
Then P (E_1) = 2/6 =1/3
P (E_2) = 4/6 = 2/3
As in throwing a coin three times we get 8 possibilities.
{HHH, HHT, HTH, THH, TTH, THT, HTT, TTT}
=>P (A |E_1) P (obtaining exactly one head by tossing the coin three times if she get 5 or 6) = 3/8
And P (A|E_2) = p (obtaining exactly one head by tossing the coin three times if she get 1, 2, 3 or4) = ½
Now the probability that the girl threw 1, 2, 3 or 4 with a die, being given that she obtaining exactly one head, is P (E_2|A).
By using bayes' theorem, we have
P (E_2|A) = $\frac{P.P(E_2).((A|E_2)}{P(E_1).P(A|E_1)+P(E_2).((A|E_2)}$
Now by substituting the value we get
$= \frac{\frac{2}{3}.\frac{1}{2}}{\frac{1}{3}.\frac{3}{8}+\frac{2}{3}.\frac{1}{2}}$
$= \frac{\frac{1}{3}}{\frac{3+8}{24}} = \frac{8}{11}$

P (E_2 | A) = 8/11

Question 11

A manufacture has three machine operators. A, B and C. The first operator A produces 1% defective items, whereas the other two operators B and C produce 5%T and 7R% defective items respectively. A is on the job for 50% of the time, B is on the job for 30% of the time and C is on the job for 20% of the time. A defective item is produced, what is the probability that it was produced by A?

Solution:

Let E_1 be the event of time consumed by machine A, E_2 be the event of time consumed by machine B and E_3 be the event of time consumed by machine C. let x be the event of producing defective items.
Then P (E_1) = 50 = 50/100 = ½
P (E_2) = 30% = 30/100 = 3/10
P(E_3) = 20% = 20/100 = 1/5
As we a headed coin has head on both sides so it will shows head.
Also, P (X|E_1) = P (defective item produced by A) = 1% = 1/100
And P (x|E_2) = P (defective item produced by B) = 5% = 5/100
And P (X| E_3) = P (defective item produced by C) = 7% = 7/100
Now the probability that item produced by machine A, being that defective item is produced, is P ($E_{]1}$| A).
By using Bayes' theorem, we have

$$P(E_1|X) = \frac{P(E_1).P(X|E_1)}{P(E_1).P(X|E_1)+P\ .P)(X|E_2)+P\ .P(X|E_3)}$$

Now by substituting the values we get

$$= \frac{\frac{1}{2}.\frac{1}{100}}{\frac{1}{2}.\frac{1}{100}+\frac{3}{10}.\frac{5}{100}+\frac{1}{5}.\frac{7}{100}}$$

$$= \frac{\frac{1}{2}.\frac{1}{100}}{\frac{1}{100}\left(\frac{1}{2}+\frac{3}{2}+\frac{7}{5}\right)}$$

$$= \frac{\frac{1}{2}.\frac{1}{100}}{\frac{1}{100}\left(\frac{1}{2}+\frac{3}{2}+\frac{7}{5}\right)}$$

$$= \frac{\frac{1}{2}}{\frac{17}{5}} = \frac{5}{34}$$

P (E_1|A) = 5/34

Question 12

A card from a pack of 52 cards is lost. From the remaining cards of the pack, two cards are drawn and are found to be both diamonds. Find the probability of the lost card being a diamond.

Solution:

Let E_1 be the event that the drawn card is a diamond, E2 be the event that the drawn card is not a diamond and A be the event that the card is lost.
As we know, out of 52 cards, 13 cards, are diamond and 39 cards are not diamond.

Then $P(E_1) = 13/52$ and $P(E_2) = 39/52$
Now, when a diamond card is lost then there are 12 diamond cards out of total 5 cards.
Two diamond cards can be drawn out of 12 diamond cards in ${}^{12}c_2$ ways.
Similarly, two diamond cards can be drawn out of 12 diamond cards in ${}^{12}c_2$ways.
Then probability of getting two cards, when one diamond card is lost, is $P(A \mid E_1)$.
Also, $P(A \mid E_1) = {}^{12}C_2 / {}^{51}C_2$
Also, $P(A \mid E_1) = {}^{12}C_2 / {}^{51}C_2$

$$= \frac{12!}{2! x\ 11!} X \frac{2! x\ 49!}{51!}$$
$$= \frac{12\ x\ 11\ x\ 10!}{2\ x\ 1\ x\ 10!} X \frac{2\ x\ 1\ x\ 49!}{51\ x\ 50\ x\ 49!}$$
$$= \frac{12\ x\ 11}{51\ x\ 50} = \frac{22}{425}$$

Now, when not a diamond card is lost then there are 13 diamond card out of total 51 cards.
Two diamond cards can be drawn out of 13 diamond cards in ${}^{13}C_2$ ways.
Similarly, two diamond cards can be drawn out of total 51 cards in ${}^{51}C_2$ ways.
Then probability of getting two cards. When card is lost which is not diamond, is $P(A \mid E_2)$.
Also, $P(A \mid E_2) = {}^{13}C_2 / {}^{51}C_2$

$$= \frac{13!}{2!\ x\ 11!} X \frac{2! x\ 49!}{51!}$$
$$= \frac{13\ x\ 12\ x\ 11!}{2\ x\ 1\ x\ 10!} X \frac{2\ x\ 1\ x\ 49!}{51\ x\ 50\ x\ 49!}$$
$$= \frac{13\ x\ 12}{51\ x\ 50} = \frac{26}{425}$$

Now the Probability that the lost card is diamond, being given that the card is lost, is $P(E_1 \mid A)$.
By using Bayes' theorem, we have:

$$P(E_1|A) = \frac{P(E_1).P(A|E_1)}{P(E_1).P(A|E_1)+P(E_2).P(A|E_2)}$$

Now by substituting the values we get

$$= \frac{\frac{1}{4}.}{\frac{1}{4}.\frac{22}{425}+\frac{3}{4}.\frac{26}{425}}$$
$$= \frac{\frac{1}{425}.\frac{22}{4}}{\frac{1}{425}\left(\frac{22}{4}+\frac{26\ x\ 3}{4}\right)}$$
$$= \frac{\frac{11}{2}}{\frac{100}{4}} = \frac{11}{50}$$

$$=> P(E_1 \mid A) = \frac{11}{50}$$

Question 13

probability that A speaks truth is 4/5. A coin is tossed. A report that a head appears. Theprobability that actually there was head is

A. 4/5
B. 1/2
C. 1/5
D. 2/5

Solution:

4/5

Explanation:
Let E_1 be the event that A speaks truth, E_2 be the event that A lie and x be the event that it appears head
Therefore, P (E_1) = 4/5
A E_1 and E_2 are the events which are complimentary to each other.
Then P (E_1) + P (E_2) = 1
=>P (E_2) = 1 – p (E_1)
=>P (E_2) = 1 – 4/5 = 1/5
If a coin is tossed it may show head or tail
Hence the probability of getting head is ½ whether A speaks A truth or A lies.
P ($X|E_1$) = P ($X|E_2$) ½
Now the probability that actually there was head, give that A speaks a truth is P ($E_1|X$).
By using Bayes' theorem, we have

$$P(E_1|X) = \frac{P(E_1).P(X|E_1)}{P(E_1).P(X|E_1)+P(E_2).P(X|E_2)}$$

Now substituting the values, we get

$$= \frac{\frac{4}{5}.\frac{1}{2}}{\frac{4}{5}.\frac{1}{2}+\frac{1}{5}.\frac{1}{2}}$$

$$= \frac{\frac{2}{5}}{\frac{2}{5}+\frac{1}{10}} = \frac{\frac{2}{5}}{\frac{5}{10}} = \frac{4}{5}$$

=>P (E_1 | X) = $\frac{4}{5}$
Therefore, correct answer is (A).

Question 14

if A and b are two events such that A ⊂ B and P(B) ≠ 0, then which of the following in correct?
A. P (A |B) = P (B) / P (A)
B. P(A| B) < P (A)
C. P (A|B) ≥ P (A)
D. None of these

Solution:

C. P (A |B) n≥ P (A)
Explanation:
A and B are two events such that A ⊂ B and P (B) ≠ 0
As A ⊂ B =>A ∩ B = A
=>P (A ∩ B) = P (A)
As A ⊂ B =>P (A) < P (B)
As we know P(A|B) = $\frac{P(A \cap B)}{P(B)} = \frac{P(A)}{P(B)} \neq \frac{P(B)}{P(A)}$ .. (1)
Consider
P (A|B) = $\frac{P(A \cap B)}{P(B)} = \frac{P(A)}{P(B)}$ ... 2
It is also known that P (B) ≤1

=>$\frac{1}{P(B)} \geq 1$
=>$\frac{P(A)}{P(B)} \geq$ P(A)
=>P(A|B) ≥ P (A) …. (3)
Hence, the correct answer is (C)

Exercise 13.4

Question 1

(i) State which of the following are not the probability distributions of a random variable. Give reasons for your answer.

(i)

X	0	1	2
P(X)	0.4	0.4	0.2

Solution:

Here we have table with values for x and P(X).
As we know the sum of all the probabilities in a probability distribution of a random Variable must be one.

i.e. $\sum_{i=1}^{n} Pi$ = 1, where P_i> 1 and I = 0, 1, 2, …., n
Hence the sum of probabilities of given table = 0.4 + 0.4 + 0.2 = 1
Hence the given table is the probability distributions of random variable.

(ii)

X	0	1	2	3	4
P(X)	0.1	0.5	0.2	-0.1	0.3

Solution:
Here we have table with value for x and P(x).
S we see from the table that P(x) = -0.1 for X = 3.
It is known that probability of any observation must always be positive that it can't be negative
Hence, the given table is not the probability distributions of a random variable.

(iii)

Y	-1	0	1
P(y)	0.6	0.1	0.2

Solution:
Here we have table with values for x and P(x)
As we know the sum of all the probabilities in a probability distribution of a random Variable must be one

i.e. i.e. $\sum_{i=1}^{n} Pi = 1$, where $P_i > 1$ and I = 0, 1, 2, …., n
Hence the sum of probabilities of given table = 0.6 + 0.1 + 0.2
= 0.9 ≠ 1
Hence the given table is not the probability distributions of random variable.

(iv)

Z	3	2	1	0	-1
P(Z)	0.3	0.2	0.4	0.1	0.05

Solution:
Here we have table with values for x and P(X)
As we know the sum of all the probabilities in a probability distribution of a random Variable must be one.
i.e. i.e. $\sum_{i=1}^{n} Pi = 1$, where $P_i > 1$ and I = 0, 1, 2, …., n
Hence the sum of probabilities of given table = 0.3 + 0.2 + 0.4 + 0.1 + 0.05
=1.05 ≠ 1
Hence, the given table is not the probability distributions of a random variable.

Question 2

An urn contains 5 red and 2 black balls. Two balls are randomly drawn. Let X Represent the number of black balls. What are the possible values if X? is X a random variable?

Solution:

Given urn containing 5 red and 2 black balls.
Let R represent red ball and B represent black ball
Two balls are drawn randomly.
Hence, the sample space of the experiment is S = {BB, BR, RB, RR}
X represents the number of black balls.
=>x (BB) = 2
NCERT Solution for Class 12 Maths Chapter 13 Probability
X (BR) = 1
X (RB) = 1
X (RR) = 0
Therefore, X is a function on sample space whose range is {0, 1, 2}
Thus, X is a random variable which can take the values 0, 1 or 2

Question 3

Let X represent the difference between the number of heads and the number of tails obtained when a coin is tossed 6 times. What are possible values of X?

Solution:

Given a coin is tossed 6 times.
X represents the difference between the number of heads and the number of tails.
=>X (6H, OT) = |6-0| = 6
X (5H, 1T) = |5-1| = 4
X (4H, 2T) = |4-2| = 2
X (3H, 3T) = |3-3| = 0
X (2H, 4T) = |2-4| = 2
X (1H, 4T) = |1-5| = 4
X (0H, 6T) = |0-6| = 6
Therefore, X is a function on Sample space whose range is {0, 2, 4, 6}
Thus, X is random variable which can take the values 0, 2, 4 or 6.

Question 4

Find the probability distribution of
(i) number of heads in two tosses of a coin.

Solution:

Given a coin is tossed twice.
Hence, the sample space of the experiment is S = {HH, HT, TH, TT}
X represents the number of heads.
=>X (HH) = 2
X (HT) = 1
X (TH) = 1
X (TT) = 0
Therefore, X is a function on sample space whose range is {0, 1, 2}
Thus, X is a random variable which can take the values 0, 1 or 2
As we know,
P(HH) = P (HT) = P(TH) = P (TT) = ¼
P (X = 0) = P (TT) = ¼
P (X = 1) = P (HT) + P (TH) = ¼ + ¼ = ½
P(X= 2) = P (HH) = ¼
Hence, the required probability distribution is,

X	0	1	2
P (X)	1/4	1/4	1/2

(ii) Number of tails in the simultaneous tosses of three coins.
Solution:
Given three coins are tossed simultaneously. Hence, the sample space of the Experiment is S = { HHH, HHT, HTH, THH, TTH, THT, HTT, TTT}
X represents the number of tails
As we see, X is a function on sample space whose range is {0, 1, 2,3}.
Thus, X is a random variable which can take the values 0, 1, 3 or 3.
P(X = 0) = P (HHH) = 1/8

P(X = 1) = P (HHT) + P (HTH) + P (THH) = 1/8 + 1/8 + 1/8 = 3/8
P(X= 2) = P (HTT) + P(THT) + P (TTH) = 1/8 + 1/8 + 1/8 3/8 +
P(X = 3) = p (TTT) = 1/8
Hence the required probability distribution is,

X	0	1	2	3
P (X)	1/8	3/8	3/8	1/8

(iii) number of heads in four tosses of a coin.
Solution:
Given four tosses of a coin.
Hence, the sample space of the experiment is.
S = {HHHH, HHHT, HHTH, HTHH, HTTH, HTHT, HHTT, HTTT, THHH, TTHH, THTH, THHT, THTT, TTHT, TTTH, TTTT}
X represents the number of heads.
As we see, X is a function on sample space whose range is {0, 1, 2, 3, 4}.
Thus, X is a random variable which can take the values 0, 1, 2, 3 or 4.
P (X = 0) = P (TTTT) = 1/16
P(X = 1) = P (HTTT) + P (TTTH) + P (THTT) + P(TTHT) = 1/16 + 1/16 + 1/16 + 1/16 = ¼
P (x = 2) = p (HHTT) + P(THHT) + P (TTHH) + (THTH) + P (HTHT) + (HTTH) = 1/16 + 1/16 + 1/16 + 1/16 + 1/16 + 1/16 + 1/16 = 6/16 = 3/8
P(x = 3) = P(THHH) + P(HTHH) + P (HHTH) = 1/16 + 1/16 + 1/16 + 1/16 = ¼
P(x = 4) = P (HHHH) = 1/16
Hence the required probability distribution is,

X	0	1	2	3	4
P(X)	1/16	1/4	3/8	1/4	1/16

Question 5

Find the probability distribution o the number of successes in two tosses of die, where a success is defined as
(i) number greater than 4
(ii) six appears on at least one die

Solution:

Given a die is tossed two times.
When a die is tossed two times then the number of observations will be (6 X 6) = 36.
Now, let X is a random variable which represents the success
Here success is given as the number greater than 4.
Now
P (x = 0) = P (number ≤ 4 in both tosses) = 4/6 X 4/6 = 4/9
P (x = 1) = P (number ≤4 in first toss and number ≥ 4 in second case) + P (number ≥ 4 in first toss and number ≤ 4 in second case) is
= (4/6 X 2/6) + (2/6 X 4/6) = 4/9
P ((X =2) = p (number ≥ 4 in both tosses) = 2/6 X 2/6 = 1/9
Hence, the required probability distribution is,

X	0	1	2
P (X)	4/9	4/9	1/9

(i)Hence success is given as six appears on at least one die.
Now P (x =0) = P (six does not appear on any of die) = 5/6 X 5/6 = 25/36
P 9 X = 1) = P (six appears at least once of the die) = (1/6 X 5/6) + (5/6 X 1/6) = 10/36 = 5/18
Hence, the required probability distribution is,

X	0	1
P (X)	25/36	5/189

Question 6

From a lot of 30 bulbs which include 6 defectives, a bulb is drawn at random with replacement. Find the probability distribution of the number of defective bulbs.

Solution:

Given a lot of 30 bubs which include 6 defectives.
Then number of non-defective bulbs = 30 – 6 = 24
As 4 bulbs are drawn at random with replacement.
Let X denotes the drawn at random with replacement.
Clearly, X can take the value of 0, 1, 2, 3 or 4.
P (X = 0) = P (4 are non- defective and 0 defective) = $4c_2 . \frac{4}{5} . \frac{4}{5} . \frac{4}{5} . \frac{4}{5} = \frac{256}{625}$
P (X = 1) = P (3 are non - defective and 1 defective) = $4c_2 . \frac{1}{5} . (\frac{4}{5})^2 = \frac{256}{625}$
P (X = 2)= P (2 are non-defective and 2 defective)= $4c_2 . (\frac{1}{5})^2 . (\frac{1}{5})^2 = \frac{96}{625}$
P (X = 3)= P (1 are non-defective and 3 defective) = $4c_2 (\frac{1}{5})^3 . \frac{4}{5} = \frac{16}{625}$
P (X = 4) = P (0 are non-defective and 4 defective) = $4c_2 (\frac{1}{5})^4 . \frac{4}{5} = \frac{1}{625}$
Hence, the required probability distribution is,

X	0	1	2	3	4
P(X)	256/625	96/625	96/625	16/625	1/625

Question 7

A coin is biased so that the head is 3 times as likely to occur as tail. If the con is tossed twice. find the probability distribution of number of tails.

Solution:

Given head is 3 times as likely to occur as tail.
Now, let the probability of ge5ting a tai biased coin be x.
=>P (T) = X
And P 9H) = 3x

For a biased coin, P (T) + p (H) = 1
=>X + 3X = 1
=>4X = 1
=>X = ¼
Hence, P (t) = ¼ and P (H) = ¾
As the coin is tossed twice, so the sample space is (HH, HT, TH, TT}
Let X be a random variable representing the number of tails.
Clearly, X can take the value of 0, 1 or 2.
P (X = 0) = P (no tail) = P (H) X P (H) = ¾ X¾ = 9/16
P (X = 1) = P (one tail) = P(HT) x P (TH) = ¾. ¼ x ¼. ¾ = 3/8
P (X = 2) = P (two tail) = P (T) x P (T) = ¼ x ¼ = 1/16
Hence, the required probability distribution is,

X	0	1	2
P(x)	9/16	3/8	1/16

Question 8

A random variable X has the following probability distribution:

X	0	1	2	3	4	5	6	7
P (X)	0	k	2k	2k	3k	k^2	$2k^2$	$7k^2$ +k

Determine
(i)k
(ii)P (X < 3)
(iii)P (X> 6)
(iv)P (0 < X < 3)

Solution:

Given a random variable X with its probability distribution.
(i)As we know the sum of all the probabilities in a probability distribution of a random Variable must be one.
i.e. i.e. $\sum_{i=1}^{n} Pi$ = 1, where P_i> 1 and I = 0, 1, 2, ..., n
Hence the sum of probabilities of given table:
=>0 + k + 2k + 2k + 3k + k^2 + $2k^2$ + $7K^2$ + k = 1
=>$10K^2$ + 9k = 1
=>$10K^2$ + 9k – 1 = 0
=>(10K-1) = 0
K = -1, 1/10
It is known that probability of any observation must always be positive that it can't be Negative.
So, k = 1/10
(ii)Now we have to find P (X<3)
P (X < 3) = P (x = 0) + (X = 1) + P (X = 2)
= 0 + k + 2k

= 3k
P (X < 3) = 3 x 1/10 = 3/10
(iii)Now we have find P(X> 6)
P (X > 6) = P (X = 7)
= $7K^2$ + k
= 7 x $(1/10)^2$ + 1/10
= 1/100 + 1/10
P (x > 6) = 17/100
(iv)Consider P (0 < X < 3) = 3 x 3/10 = 3/10
P (0 < x < 3) = P (x = 1) + p (x = 2)
= k + 2k
= 3k
P (0< x < 3) = 3 x 1/10 = 3/10

Question 9

The random variable X has a probability distribution P (x) of the following form, where k is some number:

P(X) = K. IF x=0
2k. IF x=1
3k. If x=2
0. otherwise

(a)Determine the value of k.
(b) Find P (x < 2), p (x ≤2), P (x ≥ 2).

Solution:

Given A random variable X with its probability distribution.
(a)As we know the sum of all the probabilities in a probability distribution of a random Variable must be one.
i.e. i.e. $\sum_{i=1}^{n} Pi$ = 1, where P_i> 1 and I = 0, 1, 2, …., n
Hence the sum of probabilities of given table:
Hence the sum of probabilities of given table:
=>k + 2k + 3k + 0 = 0
=>6k = 1
K = 1/6
(b) now we have to find P (x< 2)
P (x < 2) = P (x = 0) + P (x = 1)
= k + 2k
= 3k
P (X < 2) = 3 x 1/6 = ½
Consider P (x ≤2)
P (X ≤2) = p (x = 0) + P (X = 1) P (x =2)

= k + 2k + 3k
6k
P (X ≤ 2) = 6 x 1/6 = 1
Now we have to find P (x ≥ 2)
P (X ≥2) = P (x = 2) + P (X > 2)
= 3k + 0
= 3k
P (X ≥ 2) = 3 x 1/6 = ½

Question 10

Find the mean umber of heads in three tosses of a fair coin.

Solution:

Given a coin is tossed three times.
Three coins are tossed simultaneously. Hence, the sample space of the experiment is S = {HHH, HHT, HTH, THH, TTH, THT, HTT, TTT}
X represents the number of heads.
As we see, X is a function on sample space whose range is {1, 2, 3}.
Thus, x is a random variable which can take the values 0, 1, 2 or 3.
P (X = 0) = P (TTT) = 1/8
P (X = 1) = P (TTH) + P (THT) + P (HTT) = 1/8 + 1/8 + 1/8 = 3/8
P (X = 2) = P (THH) + (HTH) + P (HHT) = 1/8 + 1/8 + 1/8 = 3/8
P (X = 3) = P (HHH) = 1/8
Hence, the required probability distribution is,

X	0	1	2	3
P (X)	1/8	3/8	3/8	1/8

Therefore, mean μ
μ = E (X) = $\sum_{i=1}^{n} Pi$
Now by substituting the value we get
= 0 X $\frac{1}{8}$ + 1 X$\frac{3}{8}$ 2 X$\frac{3}{8}$ + 3 X$\frac{1}{8}$
= $\frac{3}{8}$ + $\frac{3}{4}$ + $\frac{3}{8}$ = $\frac{3 + 6 + 3}{8}$ = $\frac{12}{8}$
=> μ = E (X) = $\frac{3}{2}$ 1.5

Question 11

Two dice are thrown simultaneously. If X denote the number of sixes, find the expectation of x.

Solution:

Given a die is thrown two times.

When a die is tossed two times then the number of observations will be (6 x6) = 36
Now, let X is a random variable which represents the success and is given as six appears on at least one die.
Now
P (x = 0) P (six does not appear on any of die) = 5/6 x 5/6 = 25/36
P (X = 1) = P (six appears at least once of the die) = (1/6 x 5/6) + (5/6 x 1/6) = 10/36 = 5/18
P (x = 2) = P (six does appear on both of die) = 1/6 x 1/6 = 1/36
Hence, the required probability distribution is,

X	0	1	2
P (X)	25/36	5/18	1/36

Therefore, Expectation of X E (X)
E (X) = $\sum_{i=1}^{n} Pi$
Now by substituting the values we get
$= 0 \text{ X } \frac{25}{36} + 1 \text{ X } \frac{5}{18} + 2 \text{ X} \frac{1}{36}$
$= \frac{5}{18} + \frac{1}{18} = \frac{6}{18} = \frac{1}{3}$
=>E (X) = $\frac{1}{3}$

Question 13

Two numbers are selected at random (without replacement) from the first six positive integers. Let X denote the larger of the two numbers obtained. Find E(X).

Solution:

Given first six positive integers.
Two numbers can be selected at random (without replacement) from the first six positive integers in 6 X 5 = 30 ways.
X denote the larger of the two numbers obtained. Hence, X can take any value of 2, 3, 4, 5 or 6.
For X = 2 the possible observations are (1, 2) and (2,1)
P (X) = 2/ 30 = 1/15
For x = 3, the possible observations are (1. 3), (3, 1), (2, 3) and (3, 2),
P (X) = 4/30 = 2/15
For x = 4, the possible observations are (1, 4), (4, 1), (2, 4), (4, 2),)3, 4) and (4, 3).
P (X) = 6/30 = 1/5
For x = 5, the possible observations are (1, 5), (5, 1), (2, 5), (5, 2), (3, 5), (5, 3) (5, 4) and
P (X) = 8/30 = 4/15
For X = 6, the possible observations are (1, 6), (6, 1), (2, 6), (6, 2), (3, 6), 6, 3), (6, 4), (4, 6), (5, 6) and (6, 5)
P (x) = 10/30 = 1/3
Hence, the required probability distribution is,

X	2	3	4	5	6
P (x)	1/15	2/15	1/5	4/15	1/3

Therefore E(X) is:

E (X) = $\sum_{i=1}^{n} Pi$
Now by substituting the values we get
$= 2 \text{ X } \frac{1}{15} + 3 \text{ X } \frac{2}{15} + 4 \text{ X } \frac{1}{5} + 5 \text{ X } \frac{4}{15} + 6 \text{ X } \frac{1}{3}$
$= \frac{2}{15} + \frac{6}{15} + \frac{4}{5} + \frac{20}{15} + 2 = \frac{2 + 6 + 12 + 20 + 30}{15} = \frac{70}{15}$
=>E (X0 = $\frac{14}{3}$

Question 14

let X denote the sum of the numbers obtained when two fair dice are rolled. Find the variance and standard deviation of X.

Solution:

Given two fair dice are rolled
When two fair dice are rolled then number of observations will be 6x 6 = 36
X denote the sum of the numbers obtained when two fair dice are rolled. Hence, X can
Take an5y value of 2, 3, 4, 5, 6, 7, 8, 9, 10, 11 or 12.
For X = 2, the possible observations are (1, 1).
P (X) = 1/36
For x = 3, the possible observations are (1, 2) and (2, 1)
P 9x) = 2/36 = 1/18
For X = 4, the possible observations are (1, 3), (2,2) and (3, 1)
P(X) = 3/36 = 1/12
For X = 5, the possible observations are (1,4), (4, 1), (2, 3) and (3, 2)
P (X) = 4/39 = 1/9
For X = 6, the possible observations are (1,5), (5, 1), (2, 4), (4, 2) and (3, 3)
P (X) = 5/36
For X 7, the possible observational are (1, 6), (6, 1), (2, 5), (5, 2), (3, 4) and (4, 3).
P (X) = 6/36 = 1/6
For X 8, the possible observational are (2,6), (6, 2), (3, 5), (5, 3) and (4,4).
P (X) = 5/36
For x = 9 the possible observations are (5, 4). (4, 5), (3, 6), and (6, 3)
P (x) = 4/36 = 1/9
For x = 10, the possible observations are (5, 5), (4, 6), and (6, 4).
P (x) = 3/36 = 1/12
For x 11, the possible observations are (6, 5) and (5, 6)
P (x) = 2/36 = 1/18
For x 12, the possible observations are (6,6).
P (x) = 1/36
Hence, the required probability distribution is

x	2	3	4	5	6	7	8	9	10	11	12
P(x)	1/36	1/18	1/12	1/9	5/36	1/6	5/36	1/9	1/12	1/18	1/36

Therefore E(X) is:
E(X) = $\sum_{i=1}^{n} x_i P_i$

Now by substituting the values we get

$= 2 \times \frac{1}{36} + 3 \times \frac{1}{18} + 4 \times \frac{1}{12} + 5 \times \frac{1}{9} + 6 \times \frac{5}{36} + 7 \times \frac{1}{6} + 8 \times \frac{5}{36}$

$+ 9 \times \frac{1}{9} + 10 \times \frac{1}{12} + 11 \times \frac{1}{18} + 12 \times \frac{1}{36}$

$= \frac{1}{18} + \frac{1}{6} + \frac{1}{3} + \frac{5}{9} + \frac{5}{6} + \frac{7}{9} + \frac{10}{9} + 1 + \frac{5}{6} + \frac{11}{18} + \frac{1}{3}$

$\frac{1+3+6\ 10+10+15+21+20+18+20+18+15+11+6}{18} = \frac{126}{18}$

E (X) = 7

E (X^2) = $\sum_{i=1}^{n} x_i^2 . p(x_i)$

$= 4 \times \frac{1}{36} + 9 \times \frac{1}{18} + 16 \times \frac{1}{12} + 25 \times \frac{1}{9} + 36 \times \frac{5}{36} + 49 \times \frac{1}{6} + 64 \times \frac{5}{36}$

$+ 81 \times \frac{1}{9} + 100 \times \frac{1}{12} + 121 \times \frac{1}{18} + 144 \times \frac{1}{36}$

$= \frac{1}{9} + \frac{1}{2} + \frac{4}{3} + \frac{25}{9} + 5 + \frac{49}{6} + \frac{80}{9} + 9 + \frac{25}{3} + \frac{121}{18} + 4$

$= \frac{2+9+24+24+50+90+147+160+162+150+121+72}{18}$

$= \frac{987}{18}$

=> E(X^2) = 54.833

Then variance, var (X) = E(X^2) – $(E(X))^2$

= 54.833 – $(7)^2$

= 54.833 – 49 = 5.833

And Standard deviation = $\sqrt{var(X)}$

Question 15

A class has 15 student whose ages are 14, 17, 15, 14, 21, 17, 19, 20, 16, 18, 80, 17,16, 19, and 20 years, one student is selected in such a manner that each has some change of being chosen and the age X of the selected student is recorded. What is the probability distribution of the random variable X? Find mean, variable and standard deviation of X.

Solution:

Given the class of 15 student with their ages.

Form the given data we can draw a table

X	14	15	16	17	18	19	20	21

F	2	1	2	3	1	2	3	1

P (X = 14) = 2/15

P (X = 15) = 1/15

P (X = 16) = 2/15

P (X = 17) = 3/15

P (X = 18) = 1/15

P (X = 19) = 2/15

P (X = 20) = 3/15

P (X = 21) = 1/15

Hence, the required probability distribution is,

X	14	15	16	17	18	19	20	21

P(X)	2/15	1/15	2/5	3/15	1/15	2/15	3/15	1/15

Therefore E(X) is:

E(X) = $\sum_{i=1}^{n} x_i P_i$

$= 14 \times \frac{2}{15} + 15 \times \frac{1}{15} + 16 \times \frac{2}{15} + 17 \times \frac{3}{15} + 18 \times \frac{1}{15} + 19 \times \frac{2}{15}$
$+ 20 \times \frac{3}{15} + 21 \times \frac{1}{15}$

$= \frac{28 + 15 + 32 + 21 + 18 + 38 + 60 + 21}{15} = \frac{263}{15}$

= E(X) = 17.53

$E(X^2) = \sum_{i=1}^{n} x_i^2 . p(x_i)$

$= (14)^2 \times \frac{2}{15} + (15)^2 \times \frac{1}{15} + (16)^2 + (17)^2 \times \frac{3}{15} + (18)^2 \times \frac{1}{15}$
$+ (19)^2 \times \frac{2}{15} + (20)^2 \times \frac{3}{15} + (21)^2 \times \frac{1}{15}$

$= \frac{392 + 225 + 512 + 867 + 324 + 722 + 1200 + 441}{15} = \frac{4683}{15}$

=>E (X^2) = 312.2

Then variance, var(X) = $E(X^2) - (E(X))^2$

= 312.2- $(17.53)^2$

= 312.2 – 307.417 = 4.78

And standard deviation = $\sqrt{Var\ (X)}$

= $\sqrt{4.78}$

=>standard deviation = 2.19

Question 15

in a meeting, 70% of the members favour and 30% oppose a certain proposal. A member is selected at random and take X = 0 if he opposed, and x =1 if he is favour. Find E(x) and Var (x).

Solution:

Given: X = 0 if members oppose, and x = 1 if members are in favour.

P (x = 0) = 30% = 10/100 = 0.3

P (x = 1) = 70% = 70/100 = 0.7

Hence, the required probability distribution is,

X	0	1
P (X)	0.3	0.7

Therefore E(X) is:

E(x) = $\sum_{i=1}^{n} x_i P_i$

= 0 x 0.3 + 1 x 0.7

=>E(x) = 0.7

And $E(X^2)$ is:

E (X^2) = $\sum_{i=1}^{n} x_i^2 P_{(x_i)}$

= $(0)^2$ x 0.3 + $(1)^2$ x 0.7

=>E $(X^2) = 0.7$
Then variance, Var(x) = E (X^2) - $(E(X))^2$
= 0.7 – $(0.7)^2$
= 0.7 – 0.49 = 0.21

Question 16

the mean of the numbers obtained on throwing a di having written 1 on three faces, 2 on two faces and 5 on one face is
A. 1
B. 2
C. 5
D. 8/3

Solution:

B 2
Explanation
Given a die having written 1 on three faces, 2 on two faces and 5 on one face.
Let x be the random variable representing a number on given die.
Then x can take any value of 1, 2 or 5
The total numbers are six.
Now
P (x = 1) = 3/6 = ½
P (x= 2) = 1/3
P (x = 5) = 1/6
Hence, the required probability distribution is,

X	1	2	5
P (x)	1/2	1/3	1/6

Therefore, expectation of x E(x):
E(x) = $\sum_i^n x_i P_i$

Now by substituting the value we get

$= 1 \times \frac{1}{2} + 2 \times \frac{1}{3} + 5 \times \frac{1}{6}$
$= \frac{1}{2} + \frac{2}{3} + \frac{5}{6} = \frac{3 + 4 + 5}{6} = \frac{12}{6}$
=>E (x) = 2
Hence, the correct answer is (B).

Question 17

Suppose that two cards are drawn at random from a deck of cards. Let X be the number of aces obtained. Then the value of E(X) is
A. 37/221
B. 5/13
C. 1/13

D. 2/13

Solution:

D. 2/13
Explanation:
Given a deck of cards.
X be the number of aces obtained.
Hence, x can take value of 0, 1or2
As we know, in a deck of 52 cards, 4 cards are aces. Therefore 48 cards are non-ace cards.
P (x = 0) P (0 ace and 2 non-ace cards) = $\frac{4\,c_0 \,x\, 48c_2}{52c_2}$
= $\frac{1128}{1326}$
P (x) = P (1 ace and 1 non-ace cards) = $\frac{4_1 \;x\; 48\,c_1}{52c_2}$
= $\frac{192}{1326}$
= P (x = 2) = P (2 ace and 0 non-cards) = $\frac{4c_2 \,x\, 48\,c_0}{52c_2}$
= 6/1326
Hence, the required probability distribution is,

X	0	1	2
P (x)	1128/1326	192/1326	6/1326

Therefore, Expectation of
E(x) = $\sum_i^n x_i P_i$
= 0 x $\frac{1128}{1326}$ + 1 x $\frac{192}{1326}$ + 2 x $\frac{6}{1326}$
= $\frac{204}{1326}$
=>E(x) = $\frac{2}{13}$
Hence, the correct answer is (D).

Exercise 13.5

Question 1

A die is thrown 6 times. If' getting an on add number' is a success, what is the probability of
(i) 5 successes?
(ii) At least 5 successes?
(iii) At most 5 successes?

Solution:

We know that the repeated tosses of a dice are known as Bernoulli trials.
Let the number of successes of getting an odd number in an experiment of 6 trials be x.
Probability of getting an odd number in a single throw of a dice (P)

$= \frac{number\ \ of\ odd\ numbers\ \ on\ a\ dice}{total\ \ number\ \ of\ numbe\ rs\ on\ a\ dice} = \frac{3}{6} = \frac{1}{2}$

Thus, q = 1 – p = ½

Now, here x has a binomial distribution.

Thus, P (x= x) = ${}^{n}C_{x}q^{n-x}\,p^{x+}$, where x =, 1,2 .....n

$= {}^{6}C_{x}\,(1/2)^{6-x}\,(1/2)^{x}$

$= {}^{+6}C_{x}\,(1/2)^{6}$

(i)probability of getting 5 successes = P (x = 5)

= P (x = 5) + p (x = 6)

$= {}^{6}C_{5}\,(1/2)^{6} + {}^{6}C_{5}\,(1/2)^{6}$

= 6 x 1/64 + 6 x 1/64

= 6/64 + 1/64

= 7/64

(ii)probability of getting at most 5 successes = P (x ≤ 5)

We can also write it as: 1 – p(x>5)

= 1 - P (x = 6)

$= 1 - {}^{6}C_{6}\,(1/2)^{2+}$

= 63/64

Question 2

A A pair of dice is thrown 4 times. If getting a doublet is considered a success, find the probability of two successes.

Solution:

We know that the repeated tosses of a pair of dice are known as Bernoulli trials.

Let the number of times of getting doublets in an experiment of throwing two dice simultaneously four times be x.

Probability of getting doublets in a single throw of a pair of dice

$= \frac{\text{number of doublets possible in a pair of dice}}{\text{total number of possible pairs when two dice thrown}} = \frac{6}{36}$

$= \frac{1}{6}$

Thus, q = 1 – p = 1 – 1/6 = 5/6

Now, here x has a binomial distribution, where n = 4, p = 1/6, q= 5/6

Thus, p (x =x) = ${}^{n}C_{x}\,q^{n-x}\,Px$, where x = 0, 1, 2, ... N

$= {}^{4}C_{x}\,(5/6)^{4-x}\,(1/6)^{x}$

$= {}^{4}C_{x}\,(5^{4-x}/6^{4})$

$= 6\,(5^{2}/6^{4})$

= 6 x (25/ 1296)

= 25/216

Question 3

there are 5% defective items in a large bulk of items. What is the probability that a sample of 10 items will include not more than one defective item?

Solution:

Let there be x number of defective items in a sample of ten items drawn successively.
Now, as we can see that the drawing of the items is done with replacement. Thus, the trials are Bernoulli trials.
Now, probability of getting a defective item, p = 5/100 = 1/20
Thus, q = 1 – 1/20 = 1920
∴ we can say that x has a binomial distribution, where n = 10 and p = 1/20
Thus, p (x =x) = $^nC_x\, q^{n-x}\, p^x$, where x = 0, 1, 2 … n
= $^{10}C_x\left(\frac{19}{20}\right)^{10-x}\left(\frac{1}{20}\right)^x$
Probability of getting not more than one defective item = P (x ≤1)
= P (x = 0) + P(x = 1)
= $^{10}C_0\,(19/20)^{10}\,(1/20)^0 + {}^{10}C_1\,(19/20)^9\,(1/20)^1$
= $\left(\frac{19}{20}\right)^{10} + 10\,x\,\left(\frac{19}{20}\right)^9\left(\frac{1}{20}\right)^1$
= $\left(\frac{19}{20}\right)^9\left[\frac{19}{20}+\frac{10}{20}\right]$
= $\left(\frac{19}{20}\right)^{10}$ x $\left(\frac{29}{20}\right)$

Question 4

Five cards are drawn successively with replacement from a well –shuffled deck of 52 cards. What is the probability that?
(i) All the five cards are spades?
(ii) Only 3 cards are spades?
(iii) None is a spade?

Solution:

Let the number of spade cards among the five drawn cards be x.
As we can observe that the drawing of cards is with replacement, thus, the trails will be Bernoulli trials.
Now, we know that in a deck of 52 cards there are total 13 spade cards.
Thus, probability of drawing a spade from a deck of 52 cards
= 13/52 = ¼
Q = 1 – ¼ = 3/4
Thus, x has a binomial distribution withn = 5 and p = ¼
Thus, p (X = x) = $^nC_x q^{n-x} p^x$, where x = 0,1,2, …. n
= $^5C_x\left(\frac{3}{4}\right)^{5-x}\left(\frac{1}{4}\right)^x$
(i) Probability of drawing all five cards as spades = P (X = 5)
= $^5C_x\left(\frac{3}{4}\right)^0\left(\frac{1}{4}\right)^5$
= 1 x $\frac{1}{1024}$
= 1/1024
(ii) Probability of drawing three out five cards as spades = P (x = 3)
= $^5C_x\left(\frac{3}{4}\right)^2\left(\frac{1}{4}\right)^3$

$= 10 \times \frac{9}{16} \times \frac{1}{64}$

$= \frac{45}{512}$

(iii) Probability of drawing all five cards as non-spades = P (X = 0)

$= {}^5C_x \left(\frac{3}{4}\right)^0 \left(\frac{1}{4}\right)^5$

$= 1 \times \frac{243}{1024}$

$= \frac{243}{1024}$

Question 5

The probability that a bulb product by a factory will fuse after 150 days of use is 0.05. Find the probability that out of 5 such bulbs
(i) none
(ii) not more than one
(iii) more than one
(iv) at least one will fuse after 150 days of use.

Solution:

Let us assume that the number of bulbs that will fuse after 150 days of use in an experiment of 5 trails be x .
As we can see that the trial is made with replacement, thus, the trails will be Bernoulli trials.
It is already mentioned in the question that, p = 0.05
Thus, q = 1 – p – 0.05 = 0.95
Here, we can clearly observe that x has a binomial representation with n = 5 and p = 0.05
Thus, P (X =x) = ${}^nC_x q^{n-x} p^x$, where x = 0, 1, 2.....n
= ${}^5C_x (0.95)^{5-x}$
(I)probability of no such bulb in a random drawing of 5 bulbs = P(x = 0)
= ${}^5C_0 (0.95)^{5-0} (0.05)^0$
= $1 \times (0.95)^5$
= $(0.95)^5$
(ii)probability of not more than one such bulb in a random drawing of 5 bulbs = P ($x \leq 1$)
= P (x = 0) + p(x = 1)
= ${}^0C_0 (0.95)^{5-0}(0.05)^0 + {}^5C_1(0.95)^{5-1}(0.05)^1$
= $1 \times 0.95^5 + 5 \times (0.95)^4 \times 0.05$
= $(0.95)^4 (0.95 + 0.25)$
= $(0.95)^4 \times 102$
(iii) Probability of more than one such bulb in a random drawing of 5 bulbs = P (x> 1)
= 1 – P ($x \leq 1$)
= 1 – [$(0.95)^4 \times 1.2$]
(iv) probability of at least one such bulb in a random drawing of 5 bulbs = P ($x \geq 1$)
= 1 -P (x < 1)
= 1 – p (X = 0)
= 1 – $(0.95)^5$

Question 6

A bag consists of 10 balls each marked with one of the digits 0 to 9 if four balls are drawn successively with replacement from the bag, what is the probability that none is marked with the digit 0?

Solution:

Let us assume that number of balls with digit marked as zero among the experiment of 4 balls drawn simultaneously be x.
As we can see that balls are drawn with replacement thus, the trial is a Bernoulli trial.
Probability of a ball drawn from the bag to be marked as digit 0 = 1/10
It can be clearly observed that x has a binomial distribution with n = 4 and p = 1/10
Thus, q = 1 – p = 1 – 1/10 = 9/10
Thus, p (x= x) = $^nC_x\, q^{n-x}\, p^x$, where x = 0, 1, 2, ... n
$= {}^4C_x \left(\frac{9}{10}\right)^{4-x} \left(\frac{1}{10}\right)^x$
Probability of no ball marked with zero among the 4 balls = P (x = 0)
$= {}^4C_x \left(\frac{9}{10}\right)^{4-0} \left(\frac{1}{10}\right)^0$
$= = {}^4C_x \left(\frac{9}{10}\right)^{4} \left(\frac{1}{10}\right)^0$
$= 1 \text{ x } \left(\frac{9}{10}\right)^{4}$
$= \left(\frac{9}{10}\right)^{4}$

Question 7

in an examination, 20 question of true false type are asked. Suppose a student tosses a fair coin to determine his answer to each question. If the coin falls heads, he answers "true"; falls tails, he answers "false". find the probability that he answers at least 12 question correctly.

Solution:

Let us assume that the number of correctly answered question out of twenty question be x
Since, "head" on the coin shows the true answer and the "tail" on the coin shows the false answers.
Thus, the repeated tosses or the correctly answered question are Bernoulli trails.
Thus, p = ½ and q = 1 – p = 1 – ½ = ½
Here, it can be clearly observed that x has binomial distribution, where n = 20 and p = ½
Thus, p (X = x) = $nCxqn^{-x}p^x$, where x = 0, 1, 2 … n
$= {}^{20}C_x \left(\frac{1}{2}\right)^{20-x} \left(\frac{1}{2}\right)^x$
$= {}^{20}C_x \left(\frac{1}{2}\right)^{20}$
Probability of at least 12 questions answered correctly = p (X≥ 12)
= P (X = 12) + p (X = 13) + … + P (X = 12)

$= {}^{20}C_{12} \left(\frac{1}{2}\right)^{20} + = {}^{20}C_{13} \left(\frac{1}{2}\right)^{20} + \ldots + = {}^{20}C_{20} \left(\frac{1}{2}\right)^{20}$

$= \left(\frac{1}{20}\right)^{20} ({}^{20}C_{12} + {}^{20}C_{13} + ... + {}^{20}C_{20})$

Question 8

Suppose x has a binomial distribution B (6, ½) . Show that x = 3 is the most likely Outcome. (Hint: P (x = 3) is the maximum among all P (xi), xi = 0,1,2,3,4,5,6)

Solution:

Given x is any variable whose binomial distribution is b (6, ½)
Thus, n = 6 and p = ½
q = 1/ - p = 1 – ½ = ½
thus, P (X =x) = ${}^{n}C_{x}q^{n-x}p^{x}$, where x = 0, 1, 2… n
$= {}^{6}C_{x}\left(\frac{1}{2}\right)^{6-x}$
$= {}^{6}C_{x}\left(\frac{1}{2}\right)^{6}$
It can be clearly observed that P (x = x) will be maximum if ${}^{6}C_{x}$ will be maximum.
$\therefore {}^{6}C_{x} = {}^{6}C_{6} = 1$
${}^{6}C_{1} = {}^{6}C_{5} = 6$
${}^{6}C_{2} = {}^{6}C_{4} = 5$
${}^{6}C_{3} = 20$
Hence, we can clearly see that ${}^{6}C_{3}$ is maximum.
∴ for x = 3, P (X = x) is maximum.
Hence, proved that the most likely outcome is x = 3.

Question 9

On a multiple-choice examination with three possible answers for each of the five questions, what is the probability that a candidate would get four or more correct answers just by guessing?

Solution:

In this question, we have the repeated correct answer guessing from the given multiple Choice questions are Bernoulli trails
Let us now assume, x represents the number of correct answers by guessing in the multiple-choice set
Now, probability of getting a correct answer, p = 1/3
Thus, q = 1 – p = 1 – 1/3 = 2/3
Clearly, we have X is a binomial distribution where n = 5 and p = 1/3
∴ P (X = x) = ${}^{n}C_{x}q^{n-x}p^{x}$

$= {}^{5}C_{x}\left(\frac{1}{2}\right)^{5-x}\left(\frac{1}{3}\right)^{x}$
Hence, probability of guessing more than 4 correct answer = P (X = ≥ 4)

= P (X = 4) + P (X = 5)

$= {}^5C_4\left(\frac{2}{3}\right).\left(\frac{1}{3}\right)^4 + {}^5C_5\left(\frac{1}{3}\right)^5$

$= 5.\frac{2}{3}.\frac{1}{81} + .\frac{1}{243}$

$= \frac{11}{243}$

Question 10

A person buys a lottery ticket in 50lptteries, in each of which his chance of winning a prize is 1/100. What is the probability that he will win a prize?
(a) At least once
(b) Exactly once
At least twice?

Solution:

(a)let a represents the number of prizes winning in 50 lotteries and the trials are Bernoulli trials
Hence clearly, we have x is a binomial distribution where n = 50 and p = 1/100
Thus, q = 1 – p 1 – 1/100
∴ P (x = x) = $nCxqn^{-x}p^x$

$={}^{50}C_x\left(\frac{1}{2}\right)^{50-x}\left(\frac{1}{100}\right)^x$

Hence, probability of winning in lottery at least once = p (x ≥ 1)
= 1 – p (X <1)
= 1 – p (X = 0)

$= 1 - 50C_0\left(\frac{99}{100}\right)^{50}$

$= 1 - 1.\left(\frac{99}{100}\right)^{50}$

$= 1 - \left(\frac{99}{100}\right)^{50}$

(b) probability of winning in lottery exactly once = p (x = 1)

$= {}^{50}C_1\left(\frac{99}{100}\right)^{49}.\left(\frac{1}{100}\right)^1$

$= 50\left(\frac{1}{100}\right)\left(\frac{99}{100}\right)^{49}$

$= \frac{1}{2}\left(\frac{99}{100}\right)^{49}$

(C) Probability of winning in lottery at least twice = P (X ≥ 2)
= 1 – P (X < 2)
= 1 – P (X ≤ 1)
= 1 – [P (X = 0) + P (X = 1)]
= [1 – P (x = 0)] – P (X = 1)

$= 1 - \left(\frac{99}{100}\right)^{50} - \frac{1}{2}.\left(\frac{99}{100}\right)^{49}$

$= 1 - \left(\frac{99}{100}\right)^{49}.\left[\frac{99}{100} + \frac{1}{2}\right]$

$= 1 - \left(\frac{99}{100}\right)^{49} . \left(\frac{149}{100}\right)$

$= 1 - \left(\frac{149}{100}\right)\left(\frac{99}{100}\right)^{49}$

Question 11

Find the probability of getting 5 exactly twice in 7 throws of a die.

Solution:

Let us assume X represent the number of times of getting 5v in 7 throws of the die
Also, the repeated tossing of a die are the Bernoulli trials
Thus, probability of getting 5 in a single throw, p = 1/6
And, q = 1 – p
= 1 – 1/6
= 5/6
Clearly, we have X has the binomial distribution where n = 7 and p = 1/6
∴ P (X = X) = $^{n}C_{x}\, q^{n-x}\, p^{x}$

$= {}^{7}C_{x}\left(\frac{5}{6}\right)^{7-x} . \left(\frac{1}{6}\right)^{x}$

Hence, probability of getting 5 exactly twice in a die = P (x = 2)

$= {}^{7}C_{x}\left(\frac{5}{6}\right)^{5} . \left(\frac{1}{6}\right)^{2}$

$= 21. \left(\frac{5}{6}\right)^{5} . \frac{1}{36}$

$= \left(\frac{7}{12}\right)\left(\frac{5}{6}\right)^{5}$

Question 12

Find the probability of throwing at most 2 sixes in 6 throws of a single die.

Solution:

Let us assume X represent the number of times of getting sixes in 6 throws of a die.
Also, the repeated tossing die selection are the Bernoulli trials
Thus, probability of getting six in a single throw of die, p = 1/6
Clearly, we have X has the binomial distribution where n = 6 and p = 1/6

And, q = 1 – p = 1 – 1/6 = 5/6

$\therefore P\,(X = X) = {}^{n}C_{x}\, q^{n-x}\, p^{x}$

$= {}^{6}C_{x}\left(\frac{5}{6}\right)^{6-x}\left(\frac{1}{6}\right)^{x}$

Hence, probability of throwing at most 2 sixes = P (X ≤ 2)

= P (X = 0) + p (x = 1) + P (x = 2)

$= {}^{6}C_{0} . \left(\frac{5}{6}\right)^{6} + {}^{6}C_{1} . \left(\frac{5}{6}\right) \quad 65. \left(\frac{1}{6}\right) + {}^{6}C_{2} . \left(\frac{5^{4}}{6}\right) \quad . \left(\frac{1}{6}\right)^{2}$

$= 1. \left(\frac{5}{6}\right)^{6} + 6. \frac{1}{6} . \left(\frac{5}{6}\right)^{6} + 15. \frac{1}{36} . \left(\frac{5}{6}\right)^{4}$

$= \left(\frac{5}{6}\right)^6 + \left(\frac{5}{6}\right)^5 + \frac{5}{12}.\left(\frac{5}{6}\right)^4$

$= \left(\frac{5}{6}\right)^4 \left[\left(\frac{5}{6}\right)^2 + \left(\frac{5}{6}\right) + \left(\frac{5}{12}\right)\right]$

$= \left(\frac{5}{6}\right)^4 . \left[\frac{25+30+15}{36}\right]$

$= \frac{70}{36}.\left(\frac{5}{6}\right)^4$

$= \frac{35}{18}.\left(\frac{5}{6}\right)^4$

Question 13

It is known that 10% of certain articles manufactured are defective, what is the probability that in a random sample of 12 such articles, 9 are defective?

Solution:

Let us assume x represent the number of times selecting defected articles in a random sample space of given 12 articles.
Also, the repeated articles in a random sample space are the Bernoulli trials
Clearly, we have X has the binomial distribution where n = 12 and p = 10% = 1/10
And, q = 1 – p = 1 – 1/10 = 9/10
∴ P (X = X) = $^nC_x\, q^{n-x}\, p^x$

$= {}^{12}C_x\left(\frac{9}{10}\right)^{12-x} . \left(\frac{1}{10}\right)^x$

Hence, probability of selecting 9 defective articles ${}^{12}C_9\left(\frac{9}{10}\right)^3 . \left(\frac{1}{10}\right)^{x9}$

$= 220.\frac{9^3}{10^3}.\frac{1}{10^9}$

$= \frac{22\ x\ 9^3}{10^{11}}$

Question 14

In a box containing 100 bulbs, 10 are defective. The probability that out of a sample of 5 bulbs, none is defective is

A. 10^{10-1}
B. $(1/2)^5$
C. $(9/10)^5$
D. 9/10

Solution:

C. $(9/10)^5$
Explanation:
Let us assume X represent the number of times-selecting defected bulbs in a random sample of given 5 bulbs
Also, the repeated selected of defective bulbs from a box are the Bernoulli trials Clearly, we have X has the binomial distribution where n = 5 and p = 1 / 10

And, q = 1 – p = 1 – 1/10
∴ P (X = X) = $^nC_x\, q^{n-x}\, p^x$
$= {}^5C_x\left(\frac{9}{10}\right)^{5-x} . \left(\frac{1}{10}\right)^x$
Hence, probability that none bulb is defective = P(x = 0)
$= {}^5C_0 . \left(\frac{9}{10}\right)^5$
$= 1 . \left(\frac{9}{10}\right)^5$
$= \left(\frac{9}{10}\right)^5$
∴ Option C is correct

Question 15

the probability that a student is not a swimmer is 1/5. Then probability that out of five students, four are swimmers is
A = $^5C_4$ 1/5 $(4/5)^4$
B. $(4/5)^4$ (1/5)
C. $^5C_1$ 1/5 $(4/5)^4$
D. None of these

Solution:

A = $^5C_4$ 1/5 $(4/5)^4$
Explanation:
Let us assume X represent the number of students out of 5 who are swimmers
Also, the repeated selection of students who are swimmers are the Bernoulli trials
Clearly, we have X has the binomial distribution where n = 5
And, p = 1 – q
= 1 -+ 1/5
= 4/5
∴ P (X = X) = $^nC_x\, q^{n-x}\, p^x$
$= {}^5C_x\left(\frac{1}{5}\right)^{5-x} . \left(\frac{4}{5}\right)^x$
Hence, probability that four students are swimmers = P (x = 4)
$= {}^5C_4\left(\frac{1}{5}\right) . \left(\frac{4}{5}\right)^4$
∴ Option A is correct

MISCELLANEOUS EXERCISE

Question 1

A and B are two events such that P (A) ≠ 0 . Find P (B|A), if:
(I) A is a subset of B
(ii) A ∩ B = ϕ

Solution:

It is given that,
A and B are two events such that P (A) ≠ 0
We have, A ∩ B = A
∴ P (A ∩ B) = P (B ∩ A) = P (A)
Hence, P(B|A) = $\frac{P(B \cap A)}{P\ (A)}$
= $\frac{P\ (A)}{p\ (A)}$
= 1
(ii) we have,
∴ P (B|A) = $\frac{P(B \cap A)}{P\ (A)}$
= 0

Question 2

A couple has two children,
(i) Find the probability that both children are males, if it is known that at least one of the children is male.
(ii) Find the probability that both children are females, if it is known that the elder child is a female.

Solution:

(i) According to the question, if the coupe has two children then the sample space is:
S = {(b, b), (b, g), (g, b), (g, g)}
Assume that A denote the event of both children having male and B denote the event of having at least one of the male children
Thus, we have:
A ∩ B = {(b, b)}
P (A ∩ B) = $\frac{1}{4}$
P (A) = 1/4
P (B) = ¾
Hence, P (A\B) = $\frac{P(\ A \cap B)}{P(B)}$
By substituting the value, we get
= $\frac{\frac{1}{4}}{\frac{3}{4}}$
= 1/3

(ii)Assume that C denote the event having both children females and D denote the event of having elder child is female
∴ C = {(g, g)}
P (C) = ¼
And, D = {(g, b), (g, g)}
P (D) = (2/4)

Hence, P(C\D) = $\frac{P(C \cap D)}{P(D)}$

= $\frac{\frac{1}{4}}{\frac{2}{4}}$

= ½

Question 3

suppose that 5% of men and 0.25% of women have grey hair. A grey-haired person is selected at random. What is the probability of this person being male? Assume that There are equal number of male and females.

Solution:

Given that 5% of men and 0.25% of women have grey hair
∴ total % of people having grey hair = 5+ 0.5
= 5.25%
Hence, probability of having a selected person male having grey hair, = 5/25 = 20/21

Question 4

suppose that 90% of people are right handed. What is the probability that at most 6 of a random sample of 10 people are right-handed?

Solution:

Given that, 90% of the people are right handed
Let P denotes the probability of people that are left handed
P = 9/10 and q = 1 – 9/10 = 1/10
Now by using the binomial distribution probability of having more than 6 right handed People can be given as:

$\sum_{r=7}^{10} 10\ C_r P^r q^{n-r} = \sum_{r=7}^{10} 10\ C_r \left(\frac{9}{10}\right)^{10-r}$

Hence, the probability of having more than 6 right people:
= 1 – P (More than 6 people are right handed)
= 1 - $\sum_{r=7}^{10} 10\ C_r\ (0.09)^r\ (0.1)^{10-r}$

Question 5

An urn contains 25 balls of which 10balls bear a mark "X" and the remaining 15 bear a mark "y". A ball is drawn at random from the urn, its mark is noted down and it is replaced. If 6 balls are drawn in this way. Find the probability that:
(i) Not more than 2 will bear "y" mark.
(ii) Not more than 2 will bear "y" mark
(iii)At least one ball will bear "y" mark.
(iv) The number of balls with "x" mark and "y" mark will be equal.

Solution:

(i)it is given in the question that
Total number of balls in the urn = 25
Number of balls bearing mark "X" = 10
Number of balls bearing mark "y" = 15
Let P denotes the probability of balls bearing mark "X" and q denotes the probability of balls bearing mark "y"
P = 10/25 = 2/5 and q = 15/25 = 3/5
Now, 6 balls are drawn with replacement. Hence the number of trials is Bernoulli triangle.
Assume Z be the random variable that represents the number of balls bearing "y" mark
In the trials
∴ Z has a binomial distribution where n = 6 and p = 2/5
$P(Z = z) = n\,C_z p^{n-z} q^z$

Hence, P (All balls will bear mark "X") = P (Z = 0)
$= {}^6C_0 \left(\frac{2}{5}\right)^6$
$= \left(\frac{2}{5}\right)^6$
(ii)Probability (Not more than 2 will bear "y" mark) = P (Z ≤ 2)

= P (Z = 0) + P (Z = 1) + P (Z = 2)

$= {}^6C_0(p)\,{}^6(q)^0 + {}^6C_1(p)^5(q)^1 + {}^6C_2(p)^4\,(q)^{2+}$

$= \left(\frac{2}{5}\right)^6 + 6\left(\frac{2}{5}\right)^5\left(\frac{3}{5}\right) + 15\left(\frac{2}{5}\right)^4\left(\frac{3}{5}\right)^2$
$= \left(\frac{2}{5}\right)^4\left[\left(\frac{2}{5}\right)^2 + 6\left(\frac{2}{5}\right)\left(\frac{3}{5}\right) + 15\left(\frac{3}{5}\right)^2\right]$
$= \left(\frac{2}{5}\right)^4 = \left[\frac{175}{25}\right]$
$= 7\left(\frac{2}{5}\right)^4$
(iii)now, probability (AT least one ball will bear "y" mark) = P (Z ≥ 1)
= 1 – p (z =0)
$= 1 - \left(\frac{2}{5}\right)^6$
(iv) probability (Having equal number of balls with 'x' mark and 'Y' mark) = p(z=3)
$= {}^6C_3\left(\frac{2}{54}\right)^3$
$= \frac{20x8x27}{15625}$
$= \frac{864}{3215}$

Question 6

in a hurdle race. A player has to cross 10 hurdles. The probability that he will clear each hurdle is 5/6. What is the probability that he will knock down fewer than 2 hurdles?

Solution:

Assume that p be the probability of player that will clear the hurdle while q be the probability of player that will knock down the hurdle
∴ by binomial distribution, P (X= x) = $^{n}C_{x}p^{n-x}q^{x}$
Hence, probability (players knocking down less than 2 hurdles) = P (x < 2)
= (P = 0) + P (X = 1)
= $^{10}C_0(q)^0\ (p)^{10}C_1\ (q)\ (p)^9$
$= \left(\frac{5}{6}\right)^{10} x \left[\frac{5}{6} + \frac{10}{6}\right]$
$= \frac{5}{2} X \left(\frac{5}{6}\right)^9$
$= \frac{(5)^{10}}{2x(6)^6}$

Question 7

A die is thrown again and again until three sixes are obtained. Find the probability of obtaining the third six in the sixth throw of the die.

Solution:

From the given question, it is clear that
Probability of getting a six in a throw of die = 1/
And, probability of not getting a six = /
Let us assume, p = 1/6 and q = 5/6
Now, we have
Probability that the 2 sixes come in the first five throw of the die
$= {}^5C_2\left(\frac{1}{6}\right)^2\left(\frac{5}{6}\right)^3$
$= \frac{10\ x\ (5)^3}{(6)^6}$
Also, probability that the six come in the sixth throw = $\frac{10\ x\ (5)^3}{(6)^6}$ X $\frac{1}{6}$
$= \frac{10\ x\ 125}{(6)^6}$

$= \frac{625}{23328}$

Question 8

if a leap year is selected at random, what is the change that it will contain 53 Tuesday?

Solution:

We know that, in a leap year there are total 366 days, 52 weeks and 2 days
Now, in 52 weeks there are total 52 Tuesdays
∴ probability that the leap year will contain 53 Tuesdays is equal to the probability of Remaining 2 days will be Tuesdays

Thus, the remaining two days can be
(Monday and Tuesday), (Tuesday and Wednesday), (Wednesday and Thursday),
(Thursday and Friday), (Friday and Saturday), (Saturday and Sunday) and (Sunday and Monday)
∴ Total number of cases = 7
Cases in which Tuesday can come = 2
Hence, probability (leap year having 53 Tuesday) = 2/7

Question 9

An experiment succeeds twice as often as it fails. Find the probability that in the next six trials, there will be at least 4 successes.

Solution:

Given that probability of failure = x
And, probability of success = 2x
∴ x + 2x = 1
3x = 1
X = 1/3
2x = 2/ 3
Assume p = 1/3 and q = 2/3
Also, X be the random variable that represents the number of trials
Hence, by binomial distribution we have:
$P(X = x) = {}^{n}C_{x}\, p^{en-x} q^{x}$
∴ probability of having at least 4 successes = $P(X \geq 4)$
= P (x = 4) + P (x = 5) + P (X 6)
$= {}^{6}C_{4}\left(\frac{2}{3}\right)^{4}\left(\frac{1}{3}\right)^{2} + {}^{6}C_{5}\left(\frac{2}{3}\right)^{5}\left(\frac{1}{3}\right) + {}^{6}C_{6}\left(\frac{2}{3}\right)^{6}$

$= \frac{15\,(2)^4}{3^6} + \frac{6\,(2)^5}{3^6} + \frac{(2)^6}{3^6}$

$= \frac{31\,x\,(2)^4}{(3)^6}$
$= \frac{31}{9}\left(\frac{2}{3}\right)^{4}$

Question 10

How many times must a man toss a fair coin so that the probability of having at Least one head is more than 90%?

Solution:

Let us assume that, man tosses the coin n times. Thus, n tosses are the Bernoulli trials
∴ Probability of getting head at the toss of the coin = ½
Let us assume, P = ½ and q = ½
∴ $P(X = x) = {}^{n}C_{x}\, p^{n-x} q^{x}$

$= {}^{n}C_{x}\left(\frac{1}{2}\right)^{n-x}\left(\frac{1}{2}\right)^{x}$

$= {}^{n}C_{x}\left(\frac{1}{2}\right)^{n}$

It is given in the question that,

Probability of getting art least one head > 90/100

$\therefore P(X \geq 1) > 0.9$

$1 - (x = 0) > 0.9$

$1 - {}^{n}C_{0}.\frac{1}{2^{n}} > 0.9$

$\frac{1}{2^{n}} < 0.1$

$2^{n} > \frac{1}{0.1}$

$2^{n} > 10$

Hence, the minimum value of n satisfying the given inequality = 4

∴ the man have to toss the coin 4 or times

Question 11

In a game, a man wins a rupee foe a six and loses a rupee for any other number when a fair die is thrown. The man decided to throw a die thrice but to quit as and when he gets a six. Find the expected value of the amount he wins / loses.

Solution:

For the situation given in the equation,we have

Probability of getting a six in a throw of a die =1/6

Also, probability of not getting a 6=5/6

Now, there are three cases from which the expected value of the amount which he wins Can be calculated

(i)first case is that, if he gets a six on his first through then the required probability will be 1/6

∴ amount received by him = Rs. 1

(ii)Secondly, if he gets six on his second throw then the probability = (5/6 x 1/6)

= 5/36

∴ Amount received by him = - Rs.1 + Rs. 1

= 0

(iii)lastly if he does not get six in first two throws and gets six in his third throw then

The probability = 5/6 x 5/6 x 1/6

= 25/216

∴ amount received by him = - Rs. 1 – Rs.1 + Rs.1

= -1

Hence expected value that he can win = 1/6 -25/216

= (36 – 25)/216

= 11/216

Question 12

suppose we have four boxes A, B, C and D containing coloured marbles as given Below

Box	Marble colour		
	Red	White	Black
A	1	6	3
B	6	2	2
C	8	1	1
D	0	6	4

One of the boxes has been selected at random and a single marble is drawn from it. If the marble is red, what is the probability that it was drawn from box A?box B? box C?

Solution:

Let us assume R be the event of drawing the red marbles
Let us also assume E_A, E_B and E_C denote the boxes A, B and C respectively
Given that,
Total number of marbles = 40
Also, total number of red marbles = 15
P® = 15/40
= 3/8
Probability of taking out the red marbles from box A.,
$P(E_A|R) = \frac{P(e_A \cap R)}{P(R)}$
$= \frac{\frac{1}{40}}{\frac{3}{8}}$
= 1/15
Also, probability of taking out the red marbles from box B,
$P(E_B|R) = \frac{P(E_{B\cap R})}{P9R)}$
$= \frac{\frac{6}{40}}{\frac{3}{8}}$
= 2/5
And probability of taking out the red marbles from box C.
$P(E_C|R) = \frac{P(E_c \cap R)}{P(R)}$

$$\frac{\frac{8}{40}}{\frac{3}{8}}$$

= 8/15

Question 13

Assume that the chances of a patient having a heart attack are 40% it is also Assumed that a meditation and yoga course reduce the risk of heart attack by 30% and prescription of certain drug reduces its chances by 25% At a time a patient can choose any one of the two options with equal probabilities. It is given that after going through one of the two options the patient selected at random suffers a heart attack. Find the probability that the patient followed a course of meditation and yoga?

Solution:

Let us assume, X denotes the event having a person heart attack
A, denote event having the selected person following the course of yoga and Meditation
And, A2 denote the events having the person adopted the drug prescription
It is given in the question that
P(X) = 4.40
And, $p(A2) \quad = p\ (A2) \quad = \frac{1}{2}$
P (X|A1) = 0.40 X 0.70 = 0.28
P (X|A2) = 0.40 X 0,75 = 0.30
∴ probability (the patient suffering from a heart attack and following a course Of meditation and yoga):

$$P(A1|X) = \frac{P(A1)P(X|A1)}{P(A1)P(X|A1) + P(A2)P(X|A2)}$$

$$= \frac{\frac{1}{2}\ X\ 0.28}{\frac{1}{2}\ X\ 0.28 + \frac{1}{2}\ X\ \ 0.30}$$

$$= \frac{14}{29}$$

Question 14

if each element of a second order determinant is either zero or one, what is the Probability that the determinant is positive? (assume that the individual Entries of the determinant are chosen independently, each value being assumed with Probability ½).

Solution:

From the question, we have:
Total number of determinants of second order where the element being or 1 = $(2)^4$ = = 16
Now, we have the value of determinants is positive in following cases:

$$\begin{bmatrix} 1 & 0 \\ 0 & 1 \end{bmatrix} \begin{bmatrix} 1 & 11 \\ 0 & 11 \end{bmatrix} \begin{bmatrix} 0 \\ 1 \end{bmatrix}$$

∴ required probability = 3/16

Question 15

an electronic assembly consists of two subsystems. Say A and B From previous testing procedures, the following probability are assumed to be known:
P (A fails) = 0.2
P (B fails alone) = 0.15

P (A and B fail) = 0.15
Evaluate the following probabilities:
(i)P (A fails | B has failed)
(ii) P (A fails alone)

Solution:

(i)let us assume the events which is failed by B denoted by E_A
And, event which is failed by B is denote by E_B
It is given in the question that,
Event failed by both A, P (E_A) = 0.2
Event failed by both P($E_A \cap E_B$) = 0.15
And, event failed by B alone = P (E_B) – P ($E_A \cap E_B$)
0.15 = P(E_B) – 0.15
∴ P(E_B) = 0.30
Hence, P (E_A E_B) = $\frac{P(E_A \cap E_B)}{P(E_A)}$
= $\frac{0.15}{0.3}$
= 0.5
(ii)We have, probability where A fails alone P (E_B) – P ($E_A \cap E_B$)
= 0.2 – 0.15

Question 16

Bag | contains 3 red and 4 black balls and bag || contains 4 red and 5 black balls. One ball is transferred from bag | to bag|| and them a ball is drawn from Bag ||. The ball so drawn is found to be red in colour. Find the probability that the transferred ball in black
Chose the correct in each of the following:

Solution:

Let us firstly assume, A1 Denote the events that a red ball is transferred from bag I to ll
And A2 denote the event that a black ball is transferred from bag I to ll
∴ P(A1) = 3/7
And, P(A2) = 4/7
Let X be the event that the drawn ball is red
∴ when red ball is transferred from bag I to ll,
P(X|A1) = $\frac{5}{10}$
=$\frac{1}{2}$
And, when black ball is transferred from bag l to ll,
P(X|A2) =$\frac{4}{10}$
= $\frac{2}{5}$
Hence, P(A2|X) = $\frac{P(A2)P(X|A2)}{P(A1)P(X|A2)+P(A2)P(X|A2)}$
= $\frac{\frac{4}{7}X\frac{2}{5}}{\frac{3}{7}X\frac{1}{2}+\frac{4}{7}X\frac{2}{5}}$

$=\frac{16}{31}$

Question 17

if A and B are two events such that P (B |A) then
A. A ⊂B
B. B⊂A
C. B = ϕ
D. A = ϕ

Solution:

A.A b
Explanation:
It is given in the question that,
A and B are two events where,
P (A) ≠ 0
And, P (B|A) = 1
∴ P (B|A) = $\frac{P\ (B\ \cap A)}{P(A)}$
1 = $\frac{P\ (\ B\ \cap A)}{P\ (A)}$
P (A) = P (B ∩ A)
∴ A b
Hence, option A is correct

Question 18

if P (A|B). than of the following is correct:
A. P (B|A) < P (B)
B. P (A ∩ B) < P (A). P(B)
C. P (B|A) > P (B)
D. P (B|A) = P (B)

Solution:

C. P (B|A) > P(B)
Explanation:
Given that,
P(A|B) > P(A)
∴ $\frac{P(A\cap B)}{P(B)}$>P(A)
P(A ∩ B) > P (A). P (B)
$\frac{P(A\ \cap B)}{P(A)} > P$ (B)
P(B|A) > P(B)
Hence, option C is correct

Question 19

if A and B are any two events such that P(A) + P(B) – P(A and B) =p(A), then
A.P(B|A) = 1
B.P(A|B) = 1
C.P(B|A) = 0
D.P(A|B) = 0

Solution:

B. P (A|B) =1
Explanation:
Given that,
A and B are any two events where,
P(A) + P(B) – P (A and B) = p(A)
P (A) + P(B) – P (A ∩ B) = P(A)
P (B) – P (A ∩ B) = 0
P (A ∩ B) = P(B)
∴ P(A |B) = $\frac{P\ (A \cap B)}{P\ (B)}$
= 1
Hence, option B is correct

A Complete KIT of Education